macromedia FLASH ENABLED

KS4 GEOGRAPHY

boardworks

Coastal Processes and Landforms

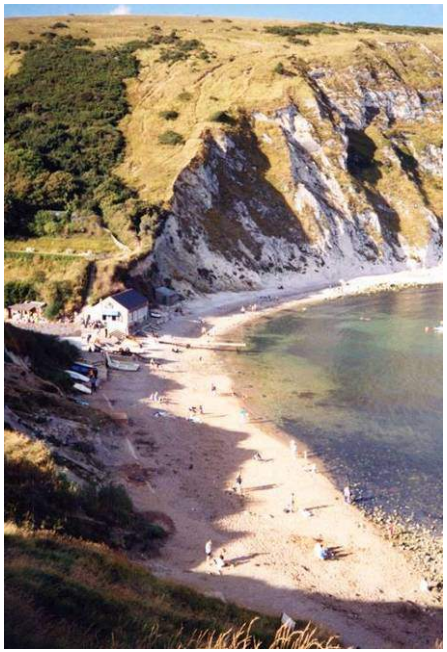

These icons indicate that teacher's notes or useful web addresses are available in the Notes Page.

This icon indicates that the slide contains activities created in Flash. These activities are not editable.

For more detailed instructions, see the *Getting Started* presentation.

© Boardworks Ltd 2005

Learning objectives

- **How do waves operate?**
- What are sub-aerial processes and why are they important?
- What processes of erosion operate at the coast?
- What landforms are created by erosion?
- What processes of transport operate at the coast?
- What landforms are created by deposition?

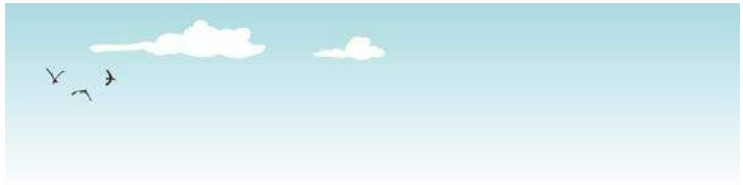

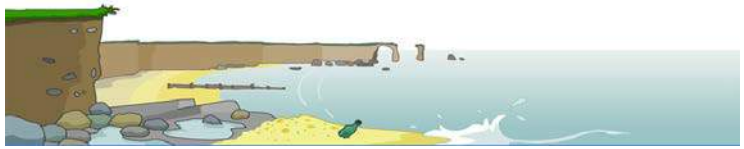

© Boardworks Ltd 2005

Why do waves break?

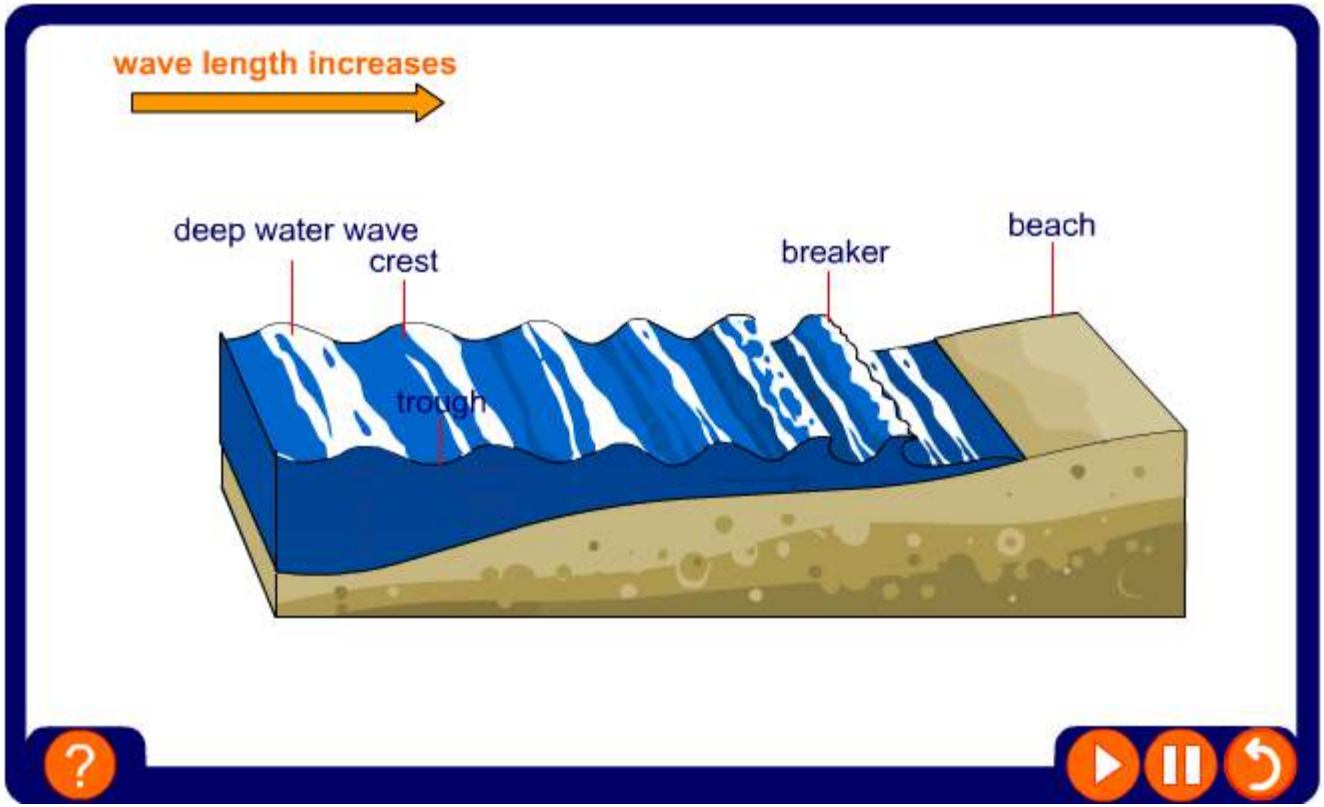

Waves are the result of the wind blowing over the sea. As they approach land they break.

The bottom of the wave touches the sand and slows down due to increased friction. The top of the wave becomes higher and steeper until it topples over.

© Boardworks Ltd 2005

Swash and backwash

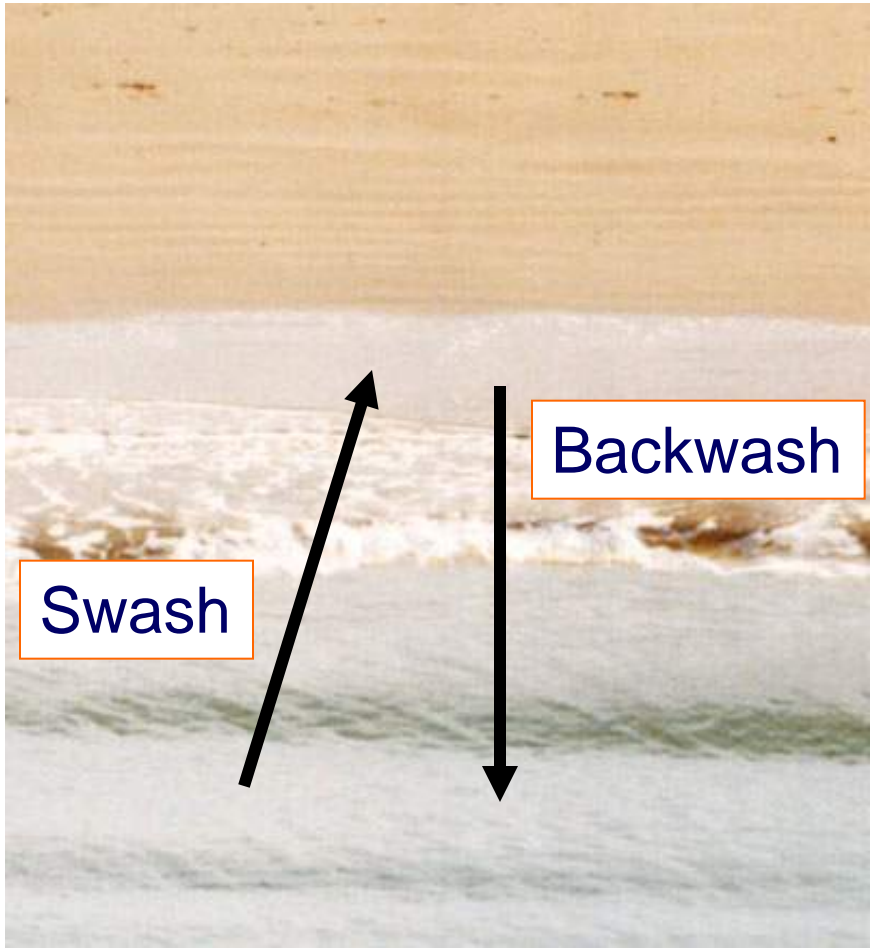

Note: *Backwash is always at right angles to the beach*

© Boardworks Ltd 2005

Why are waves generally larger in the south west?

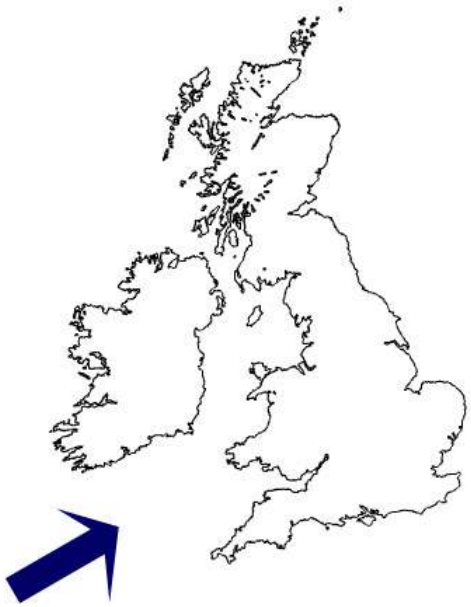

Wave energy depends on the **fetch**, the **strength** of the wind and the length of **time** over which the wind has blown.

fetch *= the distance over which the wind has blown*

Look at an atlas or a wall map to find out the largest fetch around the British Isles.

© Boardworks Ltd 2005

Types of waves

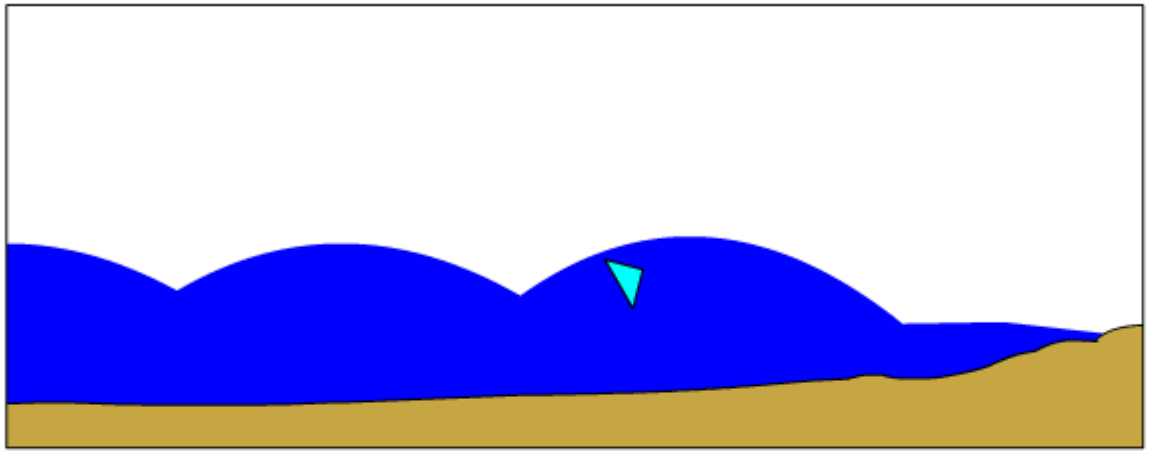

Constructive waves have a strong swash and a weak backwash. Deposition is greater than erosion.

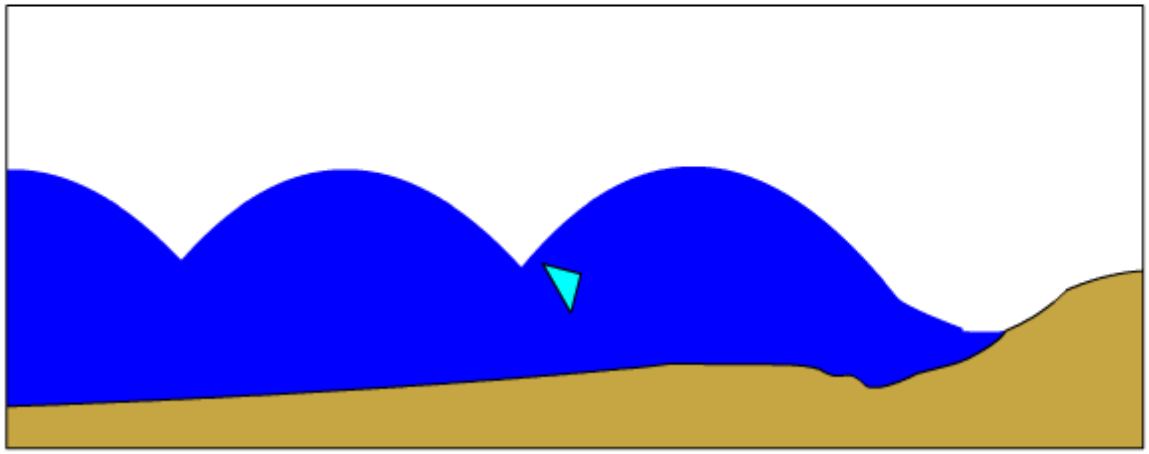

Destructive waves have a weak swash and a strong backwash. Erosion is greater than deposition.

© Boardworks Ltd 2005

What do you know about waves?

Are you up to speed on your waves?

Read the definition at the bottom and then 'shoot' the right answer...
press start to begin.

start

© Boardworks Ltd 2005

Learning objectives

- How do waves operate?
- **What are sub-aerial processes and why are they important?**
- What processes of erosion operate at the coast?
- What landforms are created by erosion?
- What processes of transport operate at the coast?
- What landforms are created by deposition?

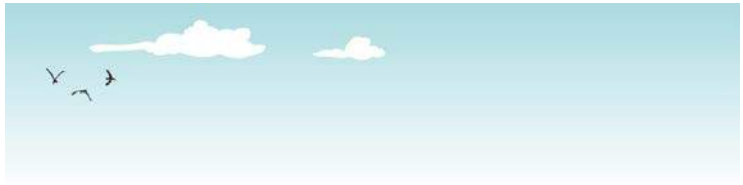

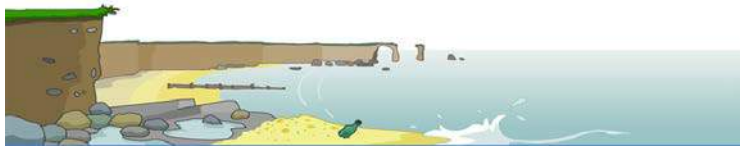

© Boardworks Ltd 2005

What are sub-aerial processes?

The coast is the narrow zone between the land and the sea.

It is worth remembering that the landscape will be influenced by processes on the land as well as the sea.

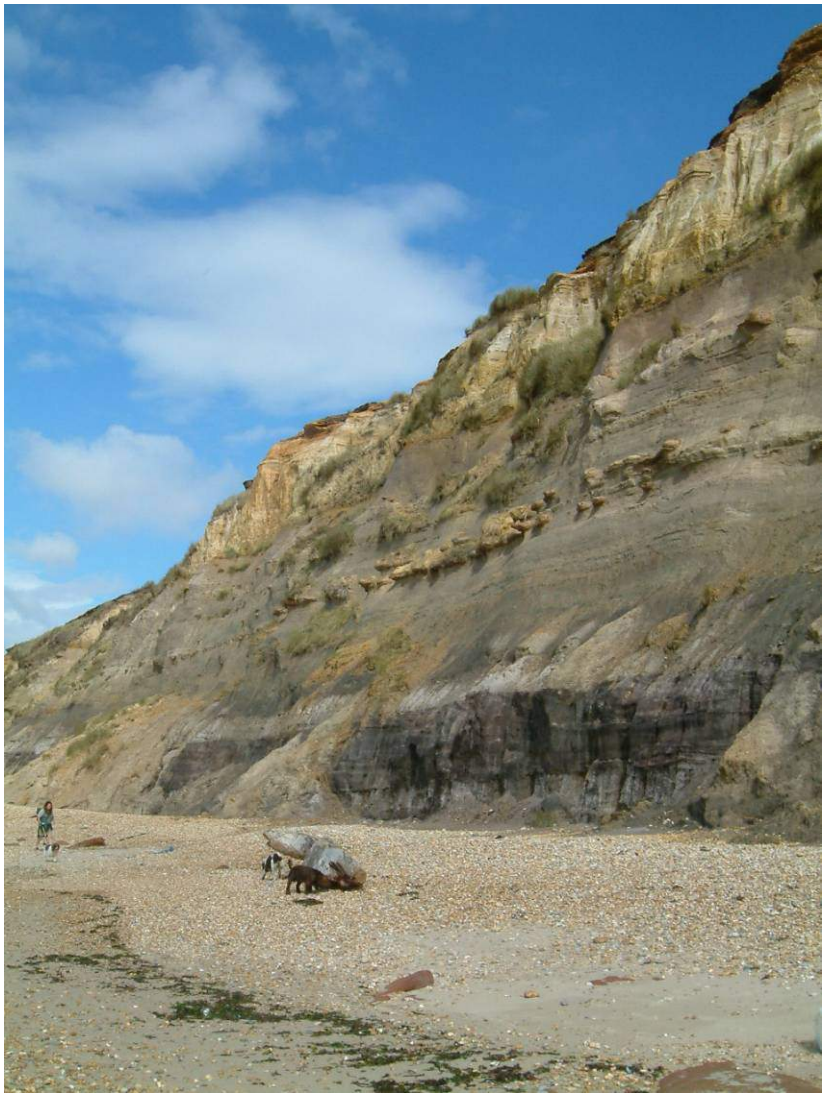

Sub-aerial processes include weathering and mass movement. These processes operate on the cliff face to weaken it and provide material for coastal erosion.

© Boardworks Ltd 2005

Impact of sub-aerial processes

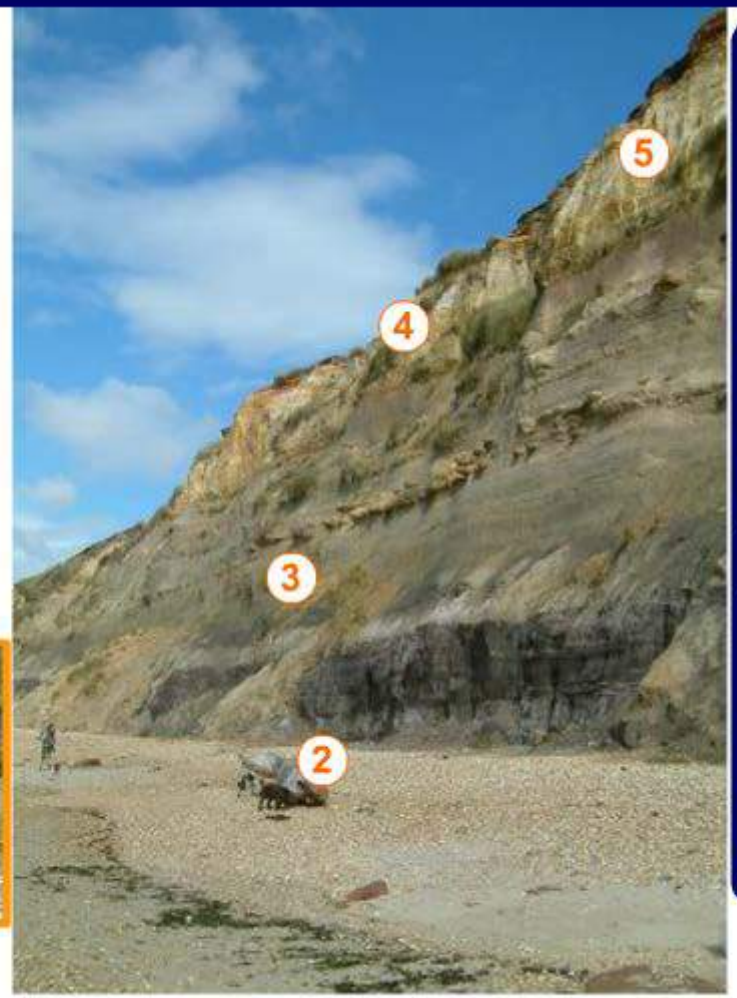

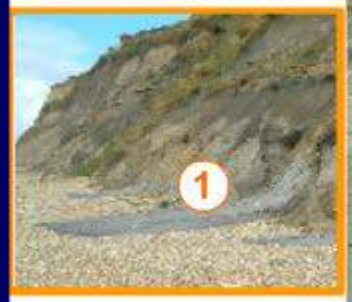

This is Hengistbury Head on the south coast of England.

How do weathering and mass movement contribute to formation of this cliff face?

Click on the 5 hotspots to find out more.

© Boardworks Ltd 2005

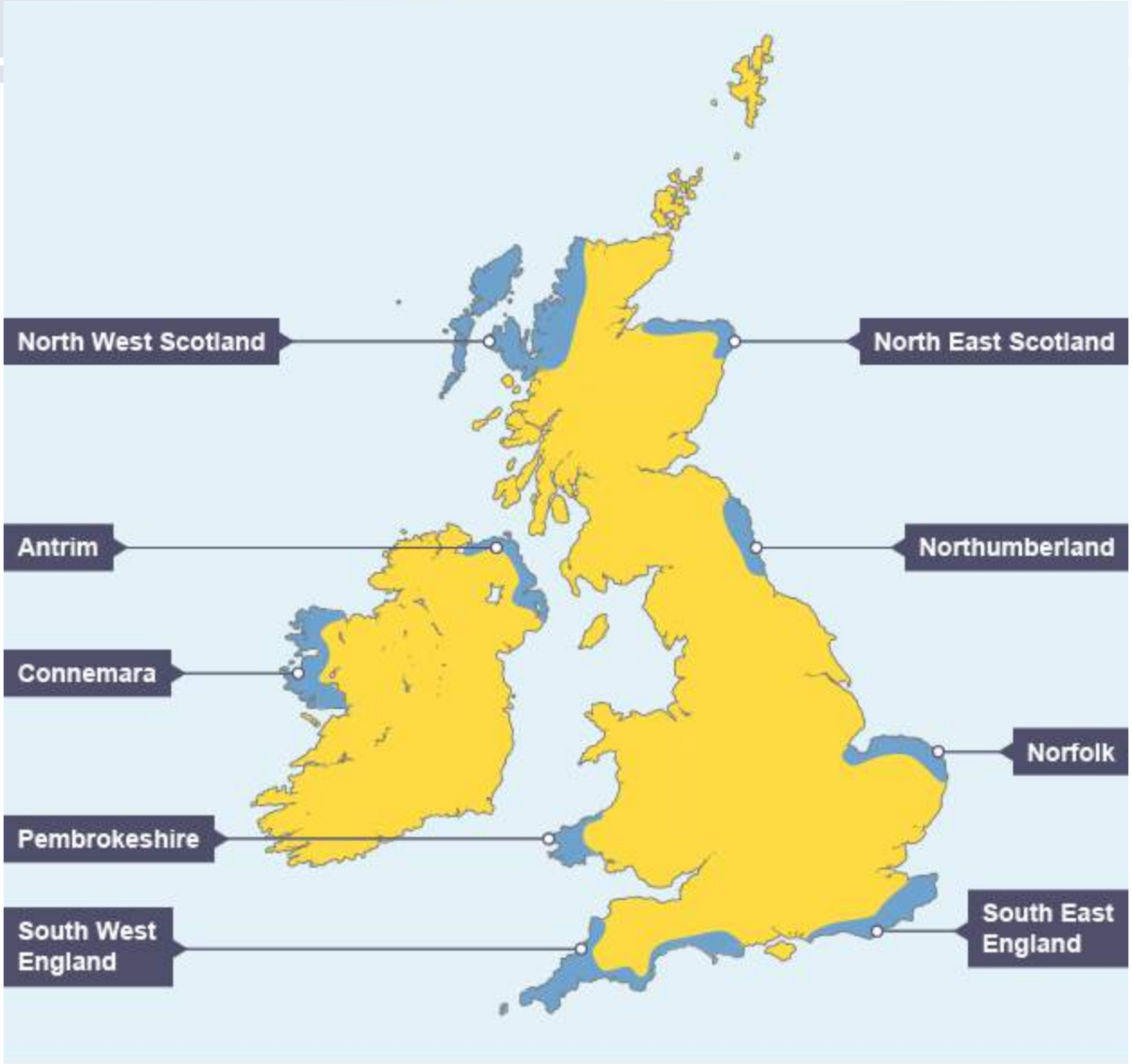

© Boardworks Ltd 2005

Learning objectives

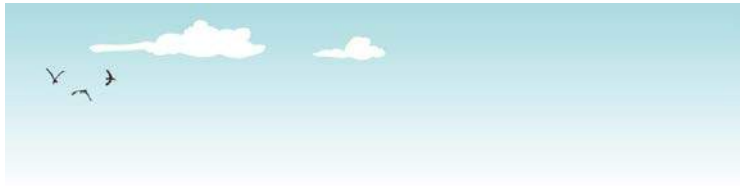

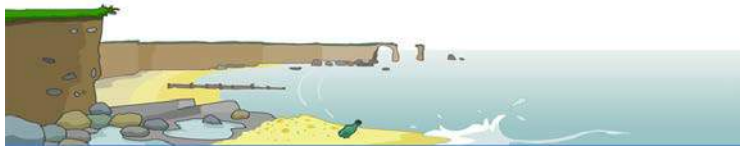

- How do waves operate?
- What are sub-aerial processes and why are they important?
- **What processes of erosion operate at the coast?**
- What landforms are created by erosion?
- What processes of transport operate at the coast?
- What landforms are created by deposition?

© Boardworks Ltd 2005

Processes of erosion

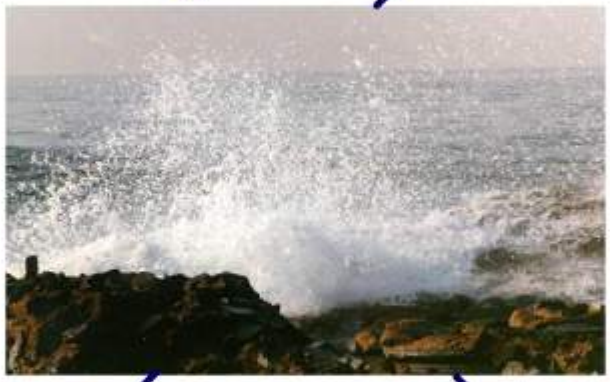

hydraulic action

corrosion

attrition

abrasion

© Boardworks Ltd 2005

Processes of erosion

Attrition

Materials carried by the waves bump into each other and so are smoothed and broken down into smaller particles.

Hydraulic action

This process involves the force of water against the coast. The waves enter cracks (faults) in the coastline and compress the air within the crack. When the wave retreats, the air in the crack expands quickly, causing a minor explosion. This process is repeated continuously.

Corrosion

This is the chemical action of sea water. The acids in the salt water slowly dissolve rocks on the coast. Limestone and chalk are particularly prone to this process.

Abrasion/Corrasion

This is the process by which the coast is worn down by material carried by the waves. Waves throw these particles against the rock, sometimes at high velocity.

© Boardworks Ltd 2005

Do you know your coastal processes?

Drag each coastal process into the correct box

Weathering	Mass movement	Erosion

Attrition

© Boardworks Ltd 2005

Learning objectives

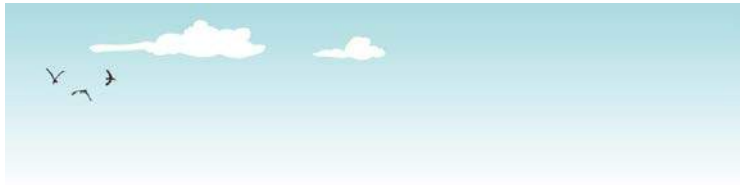

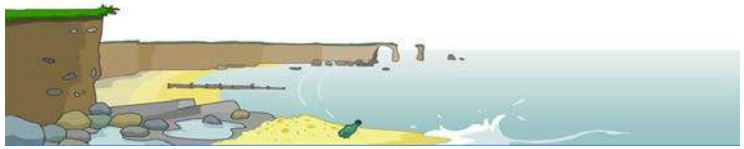

- How do waves operate?
- What are sub-aerial processes and why are they important?
- What processes of erosion operate at the coast?
- **What landforms are created by erosion?**
- What processes of transport operate at the coast?
- What landforms are created by deposition?

© Boardworks Ltd 2005

Dorset coastline

Geology of Dorset

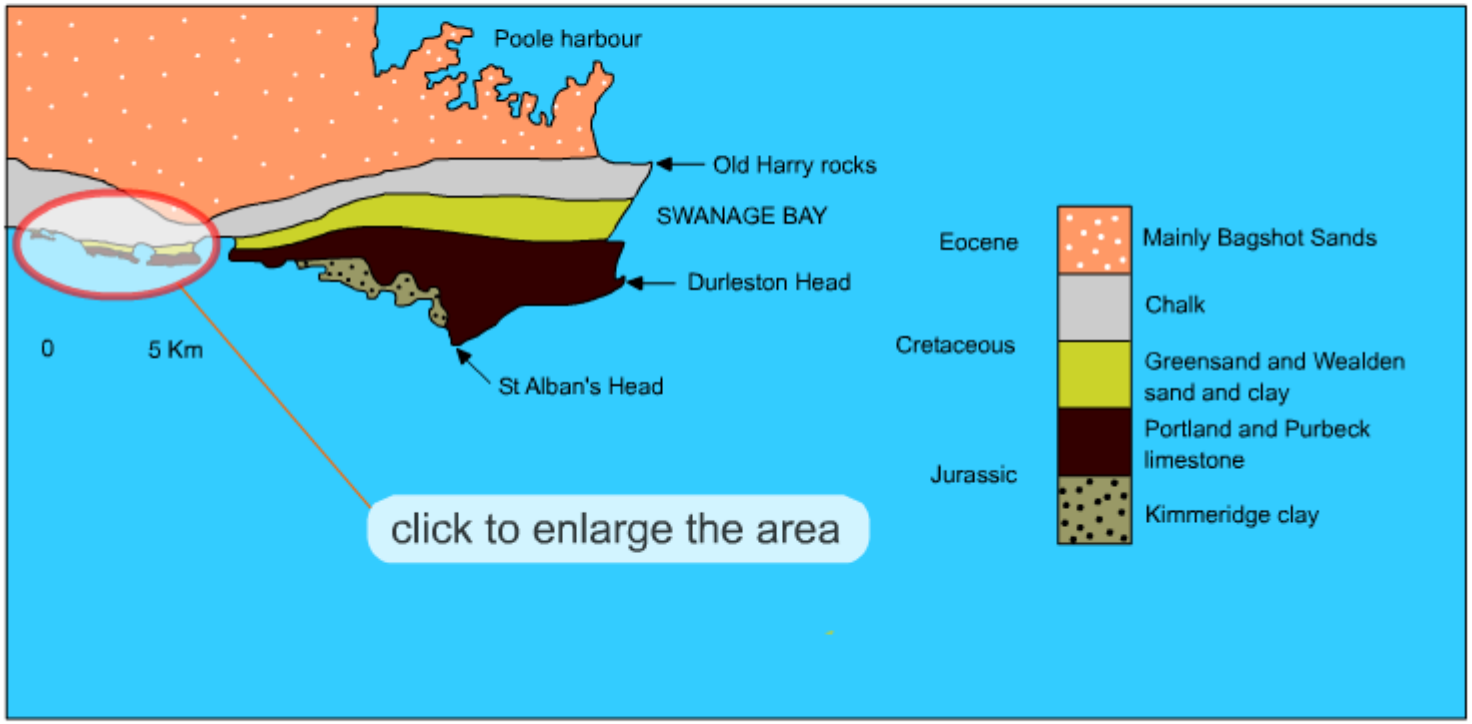

© Boardworks Ltd 2005

Landforms of coastal erosion

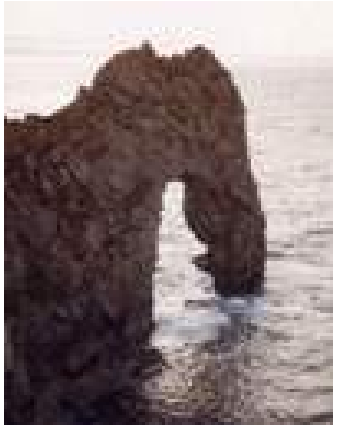

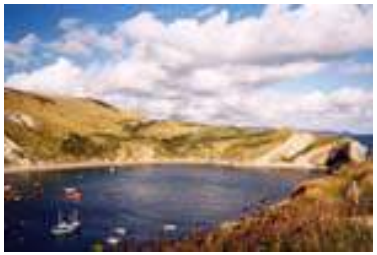

1) Headlands and Bays

2) Cliffs and Wave Cut Platforms

3) Caves, Arches, Stacks and Stumps

© Boardworks Ltd 2005

Swanage Bay

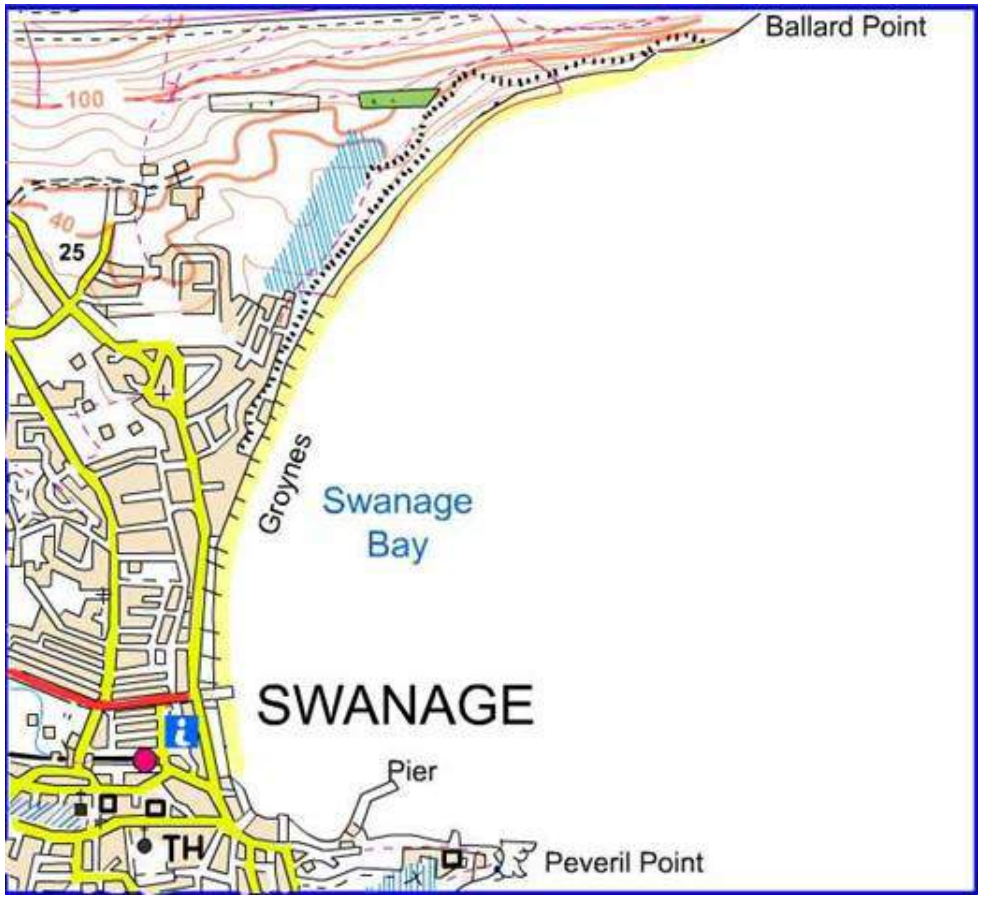

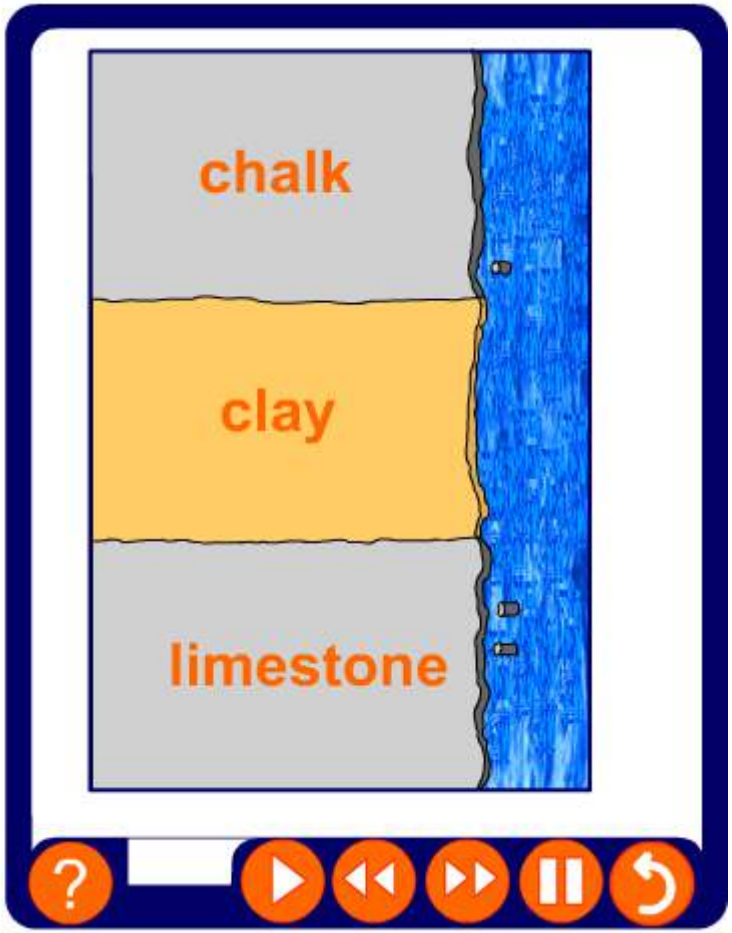

An example of headlands and bays on the Dorset coastline.

© Boardworks Ltd 2005

Headlands and bays

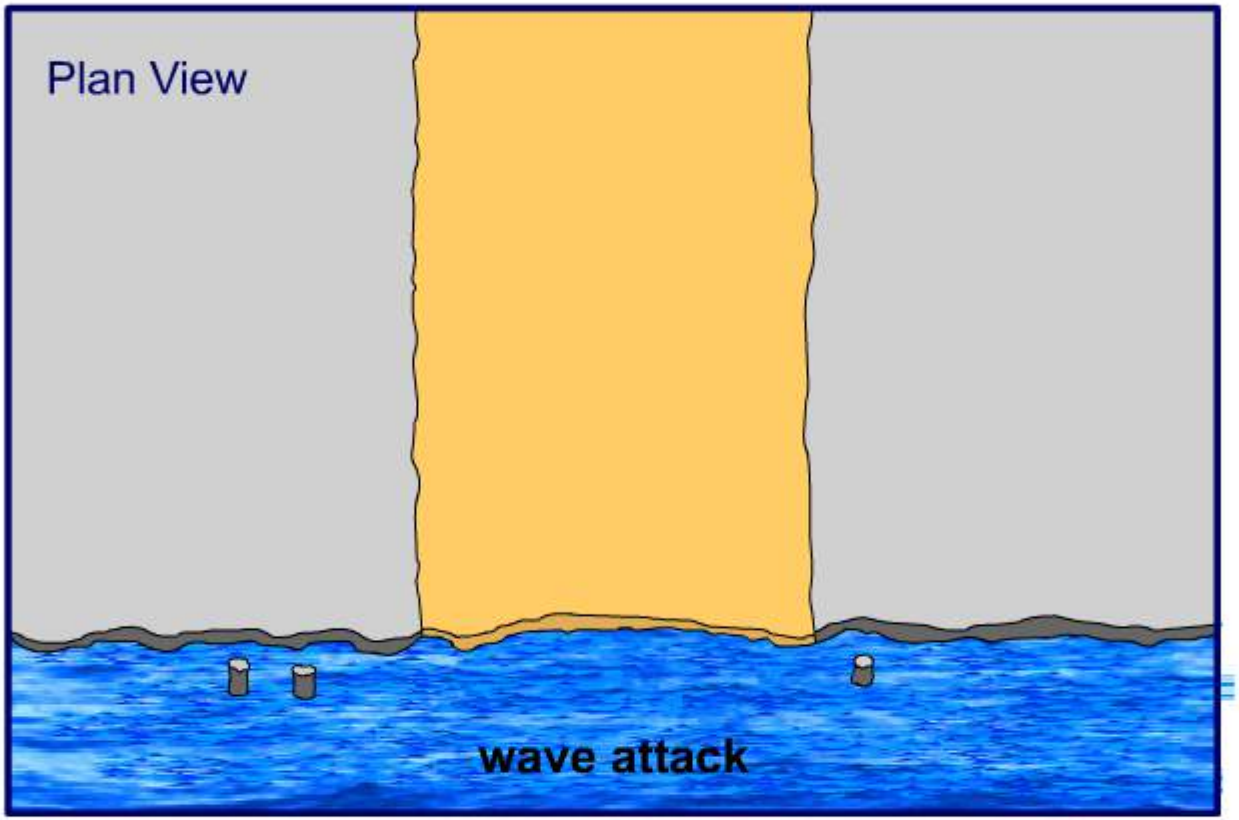

© Boardworks Ltd 2005

Task: Headlands and Bays

- Read page 122 of Nat 4/5 text book
- Copy figure 6.6 into your notes
- Copy the 6 bullet points describing the formation of headlands and bays.

© Boardworks Ltd 2005

How are cliffs and wave-cut platforms formed?

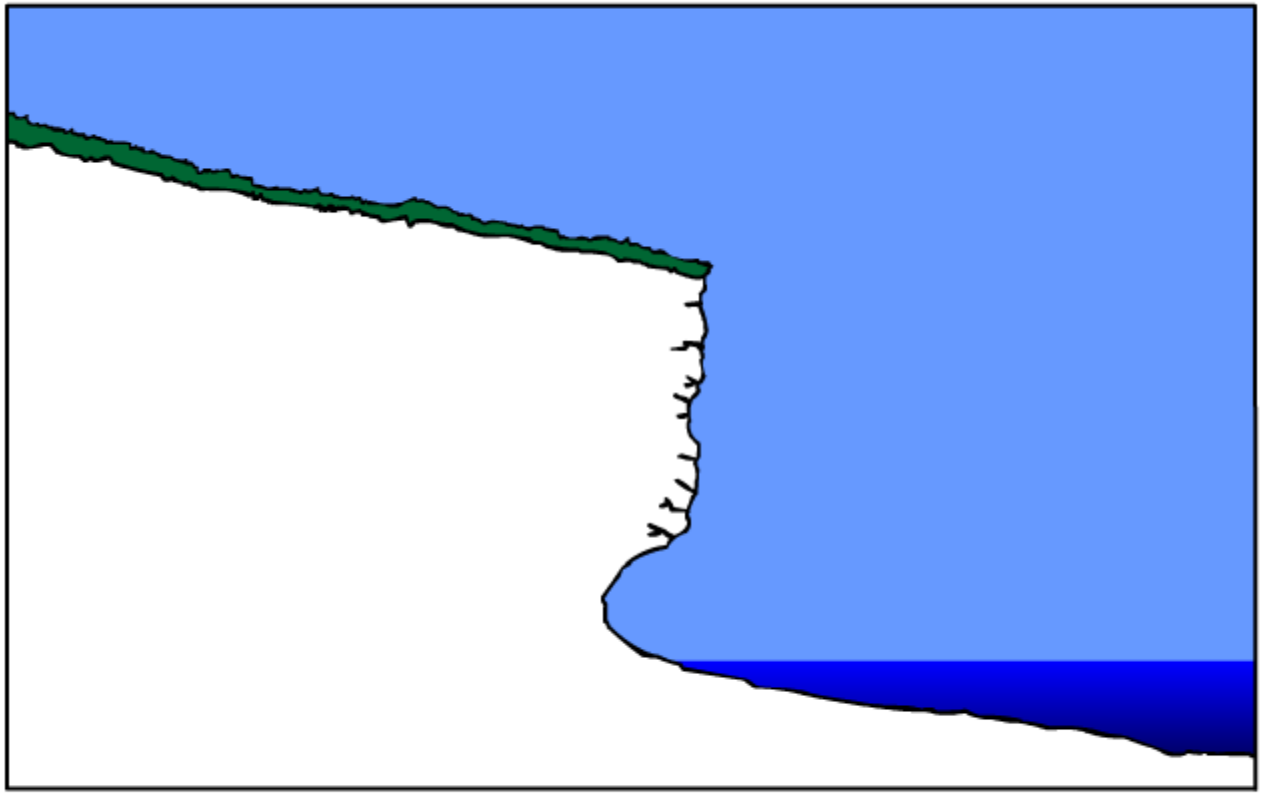

© Boardworks Ltd 2005

Wave-cut platform

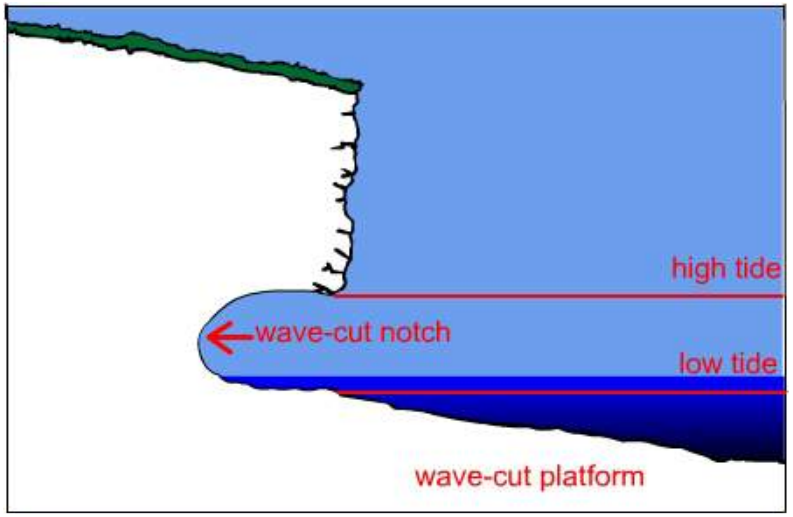

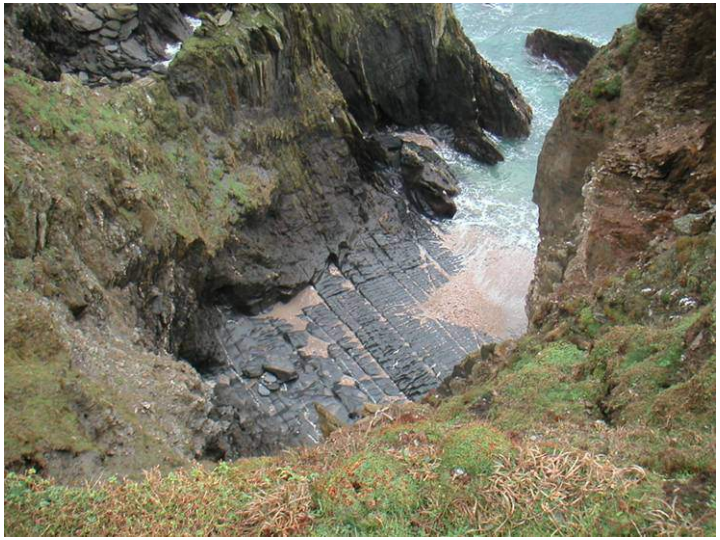

- The waves attack the base of the cliff through the processes of abrasion, corrosion, hydraulic action and attrition.
- Over time the cliff will be undercut and a **wave-cut notch** is formed.
- Eventually the cliff becomes unstable and collapses. Further cliff retreat will form a **wave-cut platform**.

© Boardworks Ltd 2005

Task: wave cut platform

- Read page 121 and122 of Nat 4/5 text book
- Copy figure 6.4 into your notes
- Copy the 7 bullet points describing the formation of wave cut platforms.

© Boardworks Ltd 2005

Caves, arches, stacks and stumps

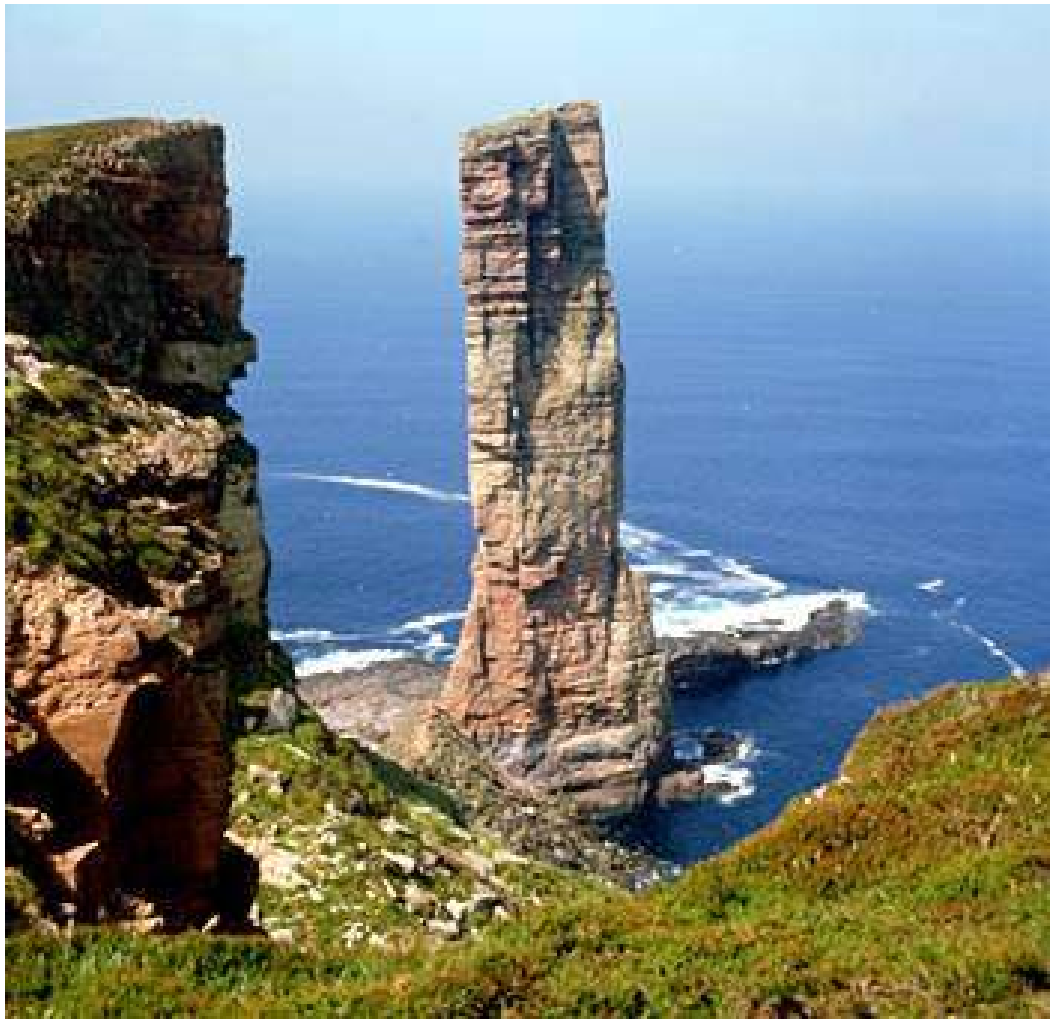

Can you identify this famous Scottish Landmark?

What do you think formed this feature??

© Boardworks Ltd 2005

How are caves, arches, stacks and stumps formed?

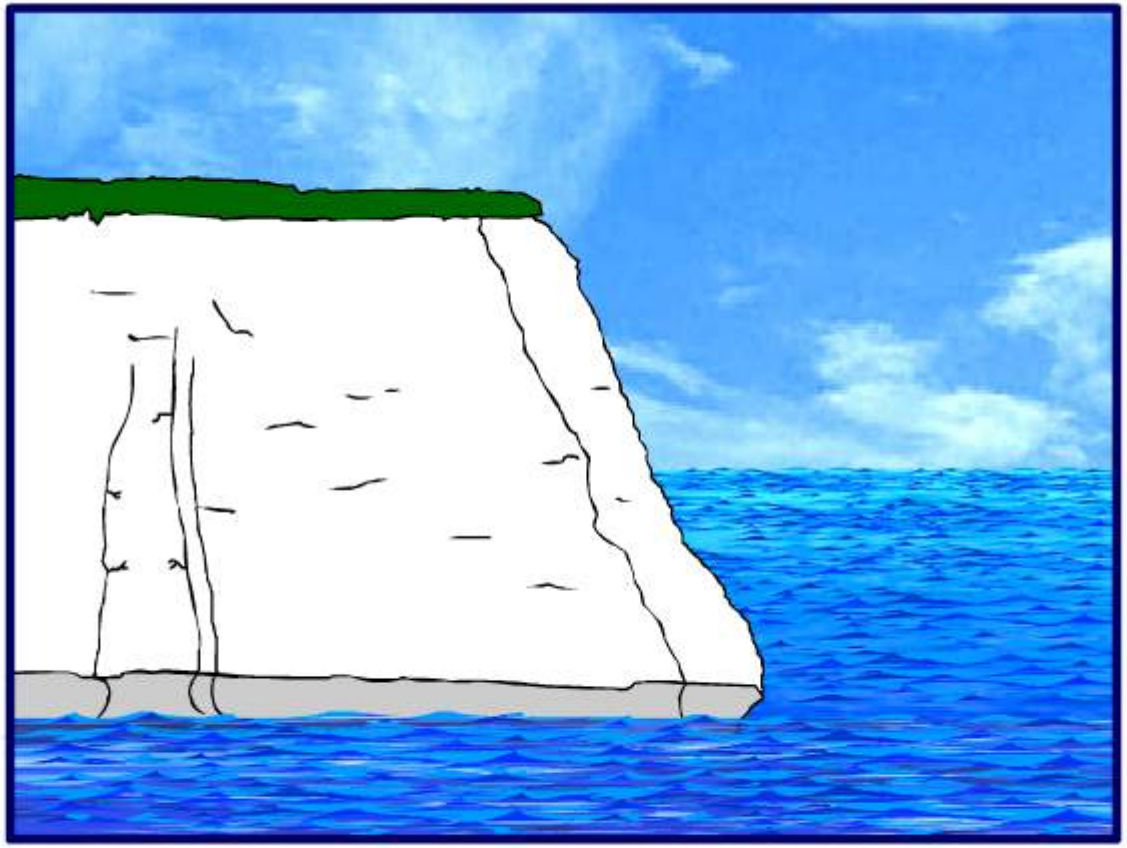

© Boardworks Ltd 2005

Caves, arches, stacks and stumps

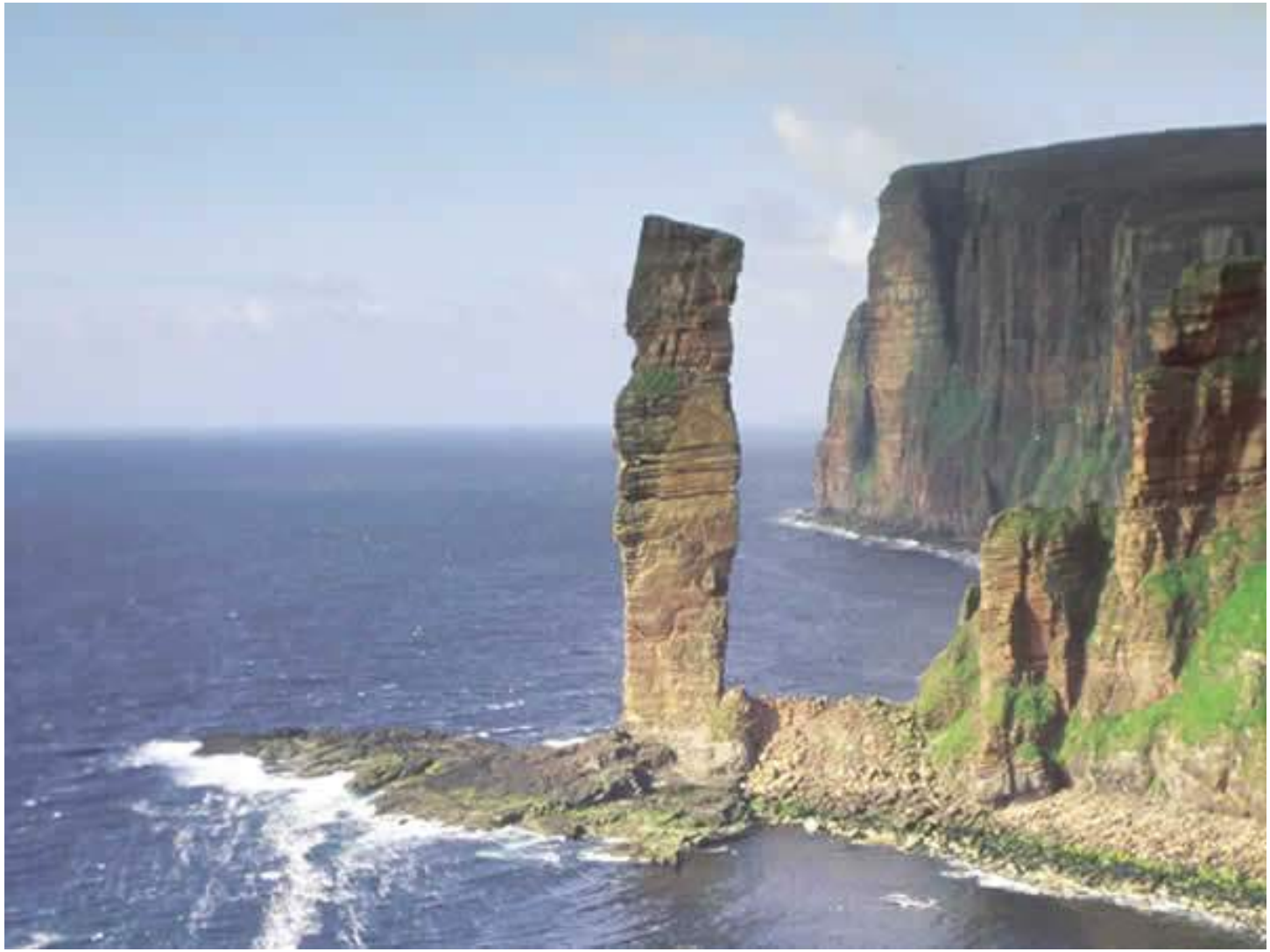

© Boardworks Ltd 2005

Caves, arches, stacks and stumps

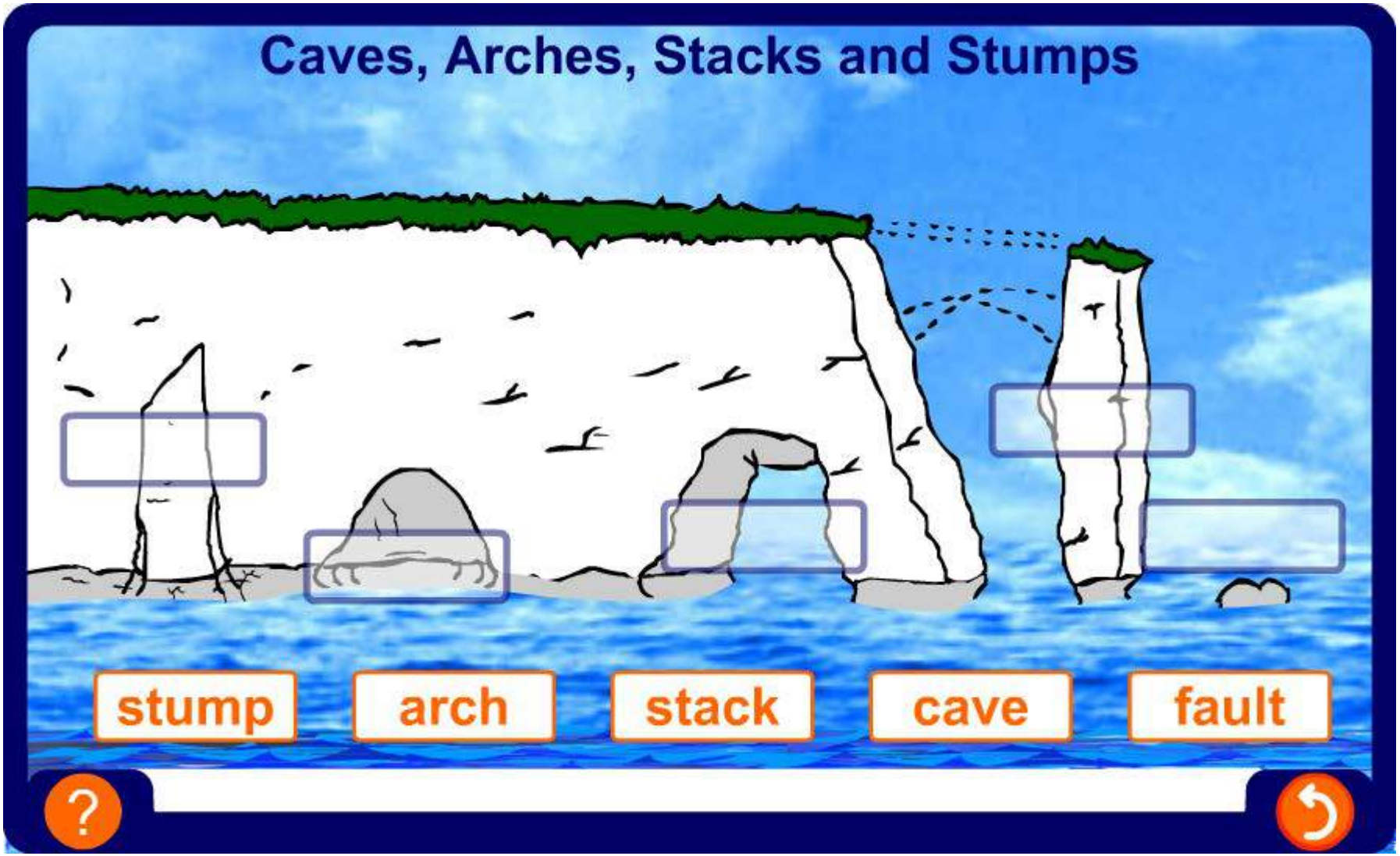

© Boardworks Ltd 2005

The formation of caves, arches, stacks and stumps

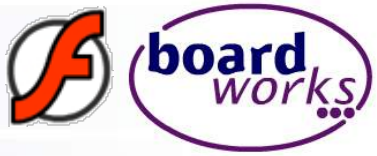

1. The sea cuts through to form an arch.
2. Over time the stack is undercut and collapses.
3. The cave is widened and deepened.
4. The roof of the arch becomes too heavy and collapses.
5. Abrasion and hydraulic action erode the fault to form a cave.
6. Lines of weakness such as faults occur in headlands.
7. A stump is the remains of the eroded stack.
8. The sea erodes the foot of the arch and widens it.
9. Part of the former cliff is now isolated as a stack.

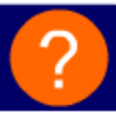

solve

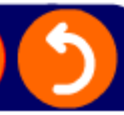

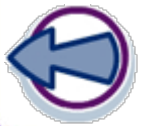

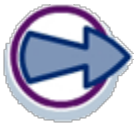

© Boardworks Ltd 2005

Task: Caves, Arches and Stacks

- Read page 123 and 124 of Nat 4/5 text book
- Copy figure 6.7 into your notes
- Copy the 9 bullet points describing the formation of caves, arches and stacks.

© Boardworks Ltd 2005

Caves, arches, stacks and stumps

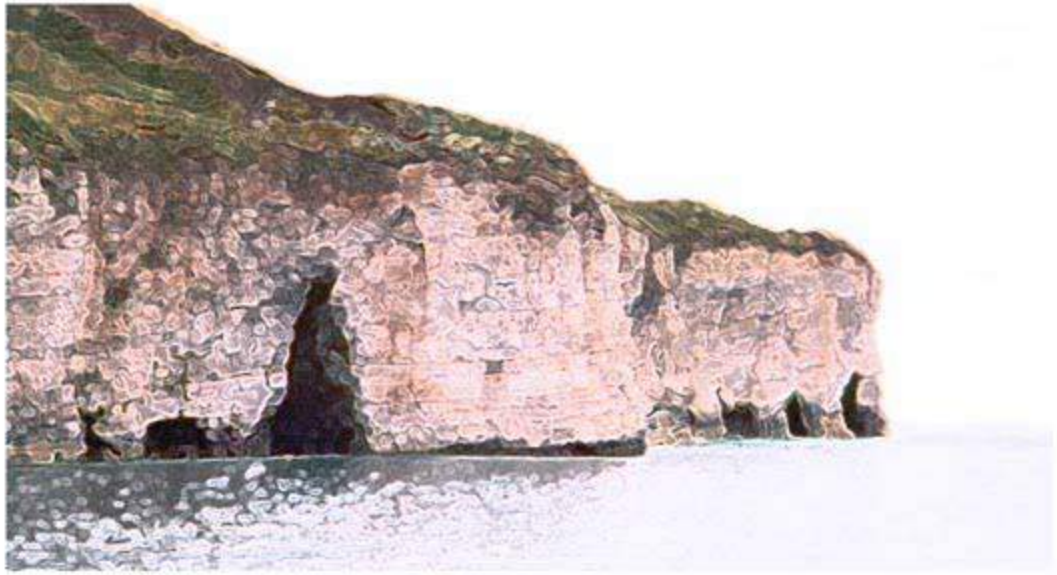

What do you think will happen to this coastal landscape over time?

© Boardworks Ltd 2005

If these photos were taken of one headland over time, which of these landforms would be the first to be formed?

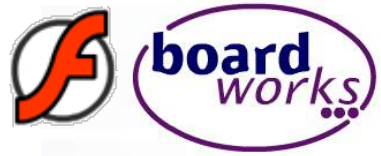

Order the photos in the correct sequence to form a stump.

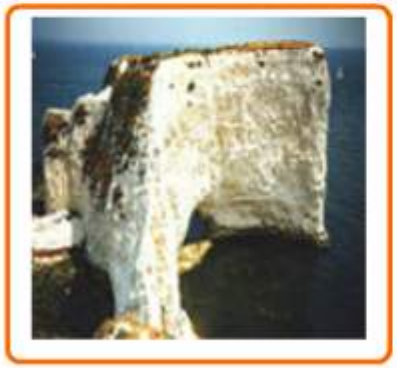

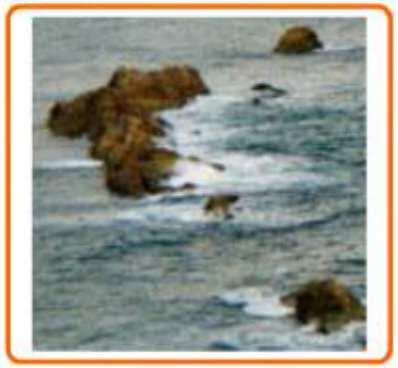

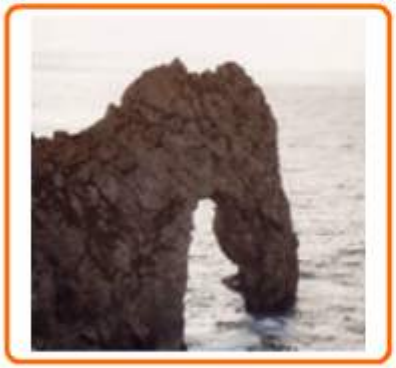

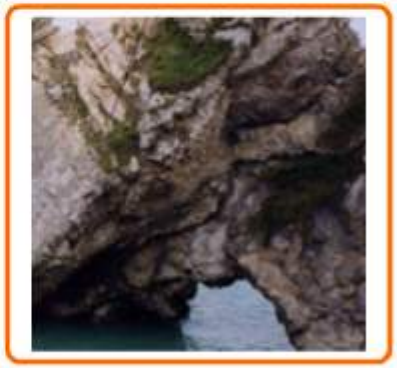

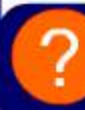

solve

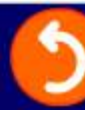

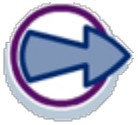

© Boardworks Ltd 2005

Learning objectives

- How do waves operate?
- What are sub-aerial processes and why are they important?
- What processes of erosion operate at the coast?
- What landforms are created by erosion?
- **What processes of transport operate at the coast?**
- What landforms are created by deposition?

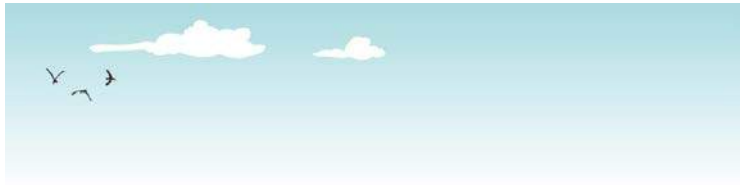

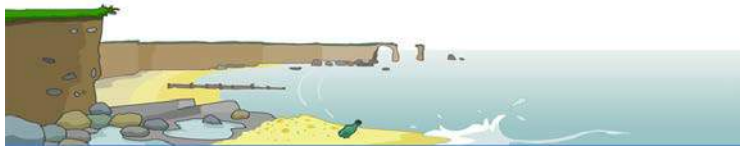

© Boardworks Ltd 2005

How is sediment transported along the coast?

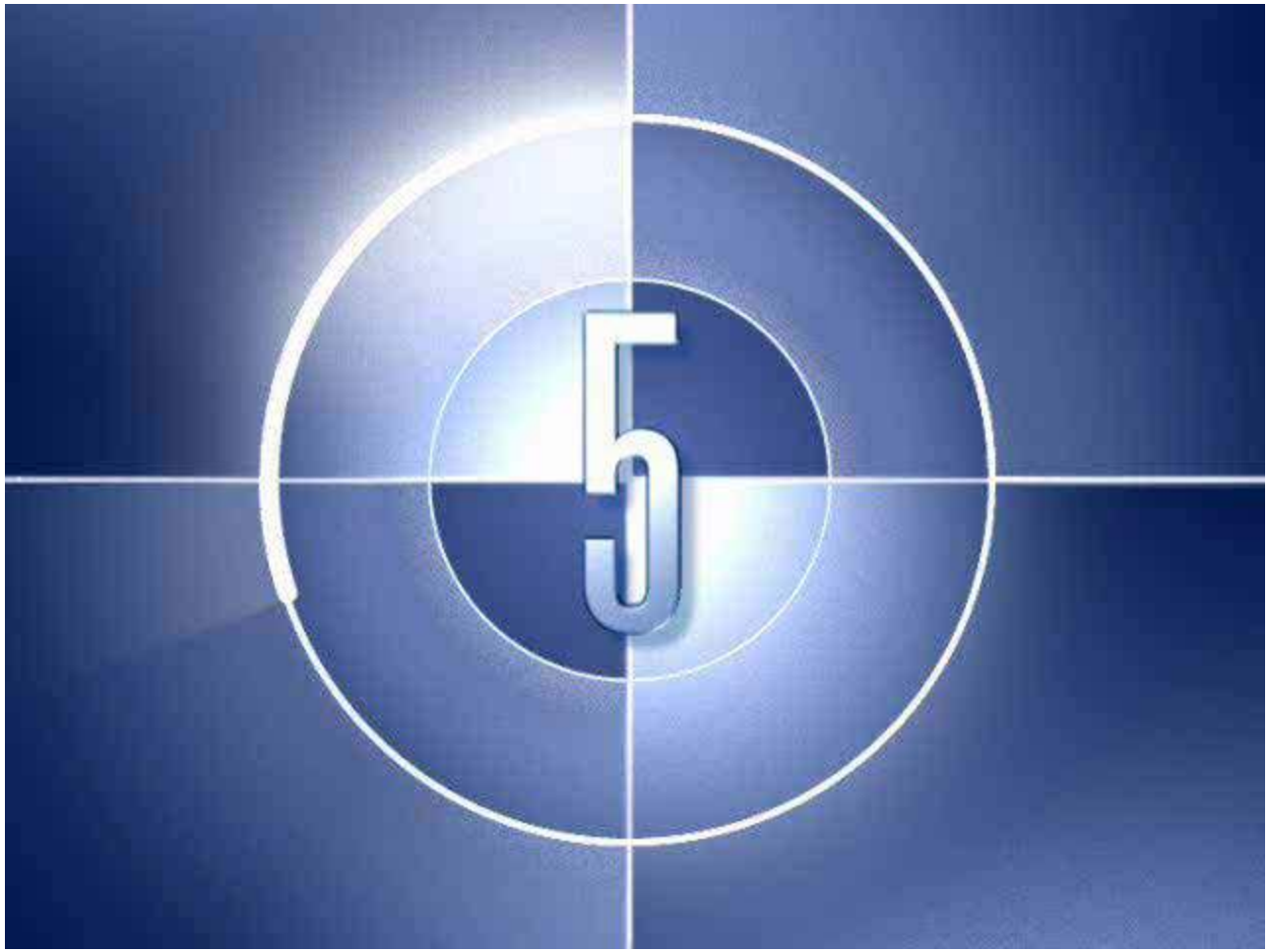

© Boardworks Ltd 2005

How is sediment transported along the coast?

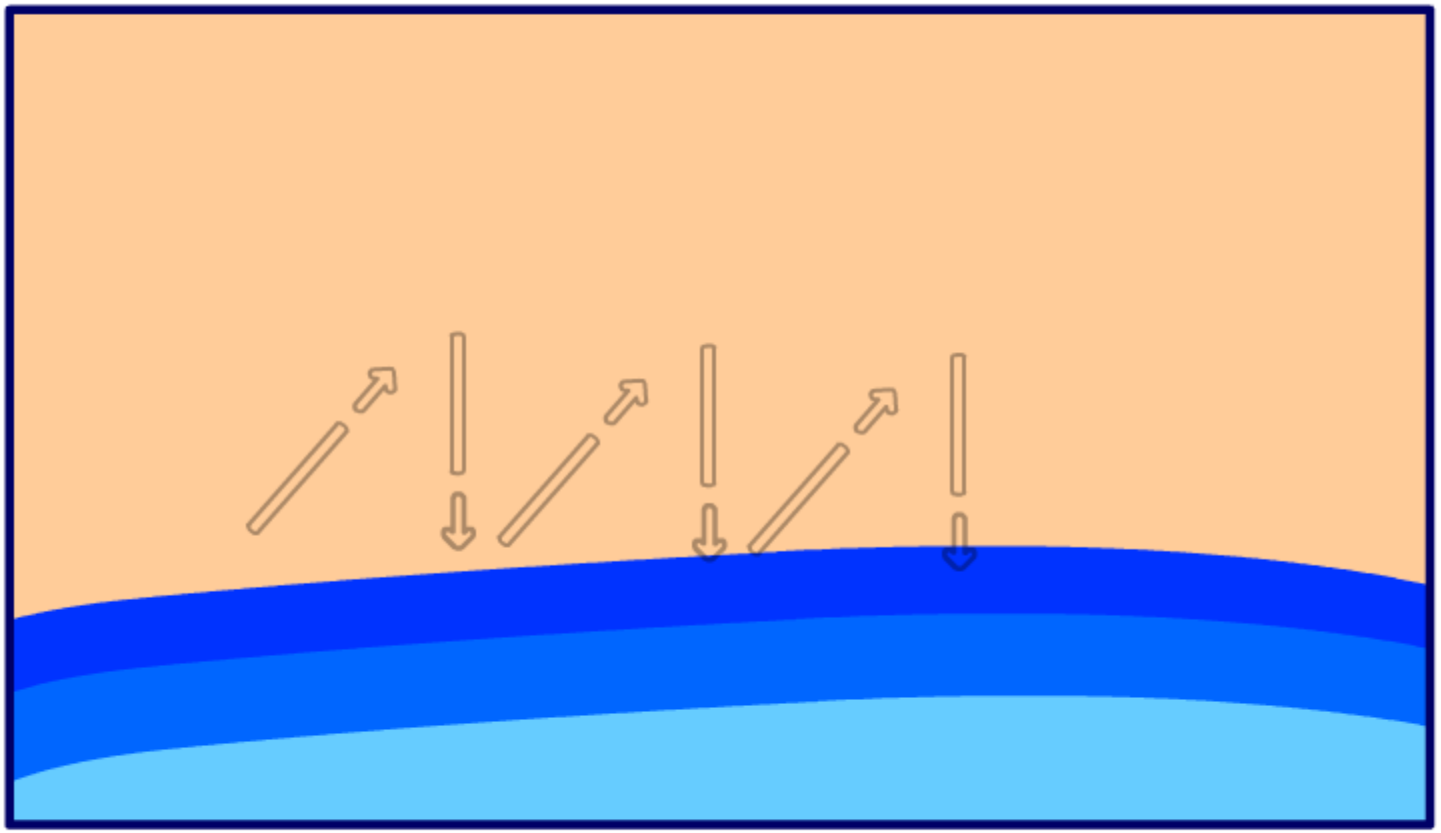

© Boardworks Ltd 2005

Longshore drift

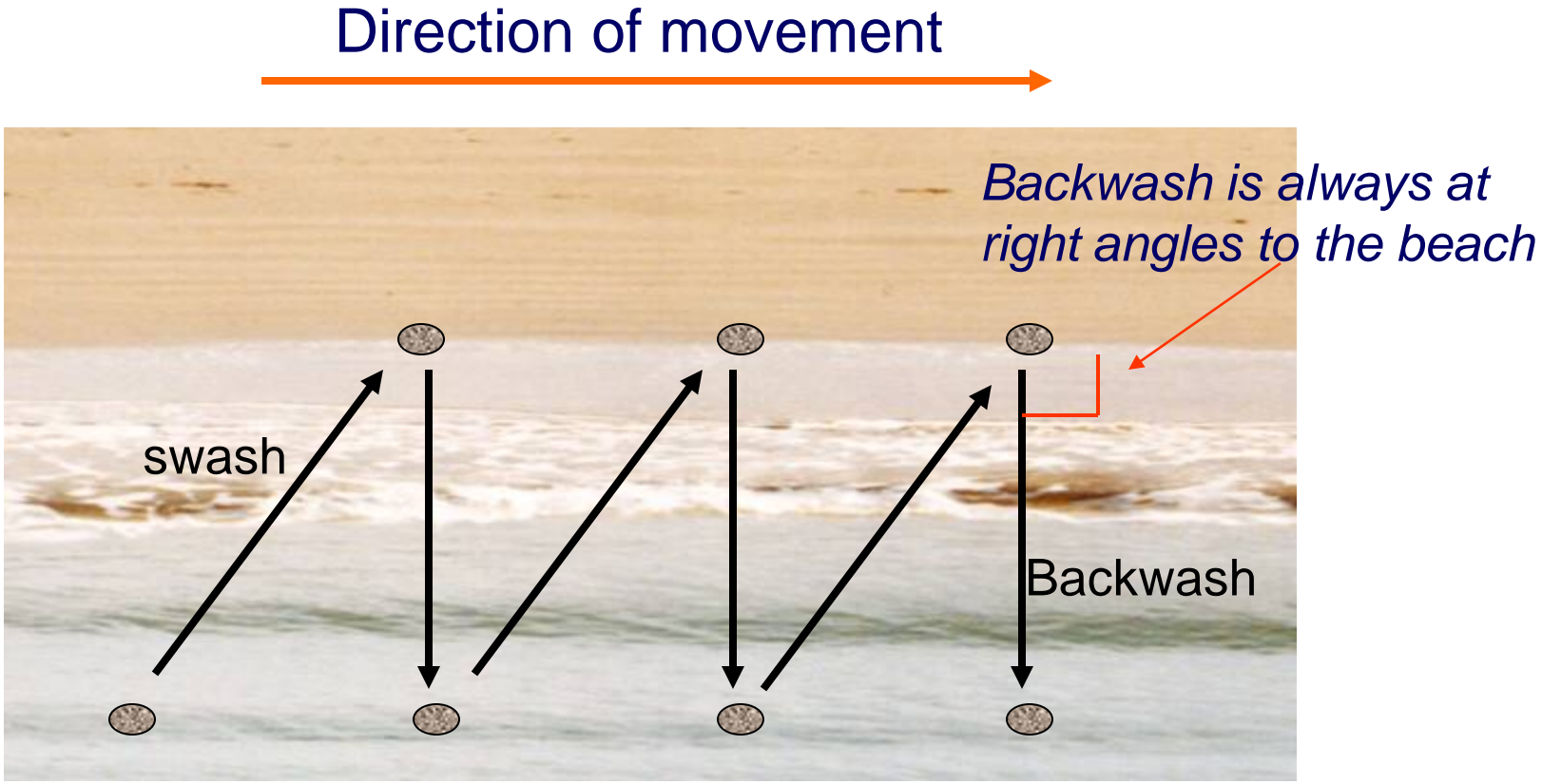

This movement of sediment along the coastline is called **longshore drift**.

© Boardworks Ltd 2005

Longshore drift

1) Read the information of Page 100-101 (Geog.Scot 1) on Coastal Erosion and Transport.
2) In you jotters, draw a diagram to explain how Longshore drift moves stones and sand along a beach.
3) What influence does the Wave Direction have on the movement of particles?

© Boardworks Ltd 2005

Examination question

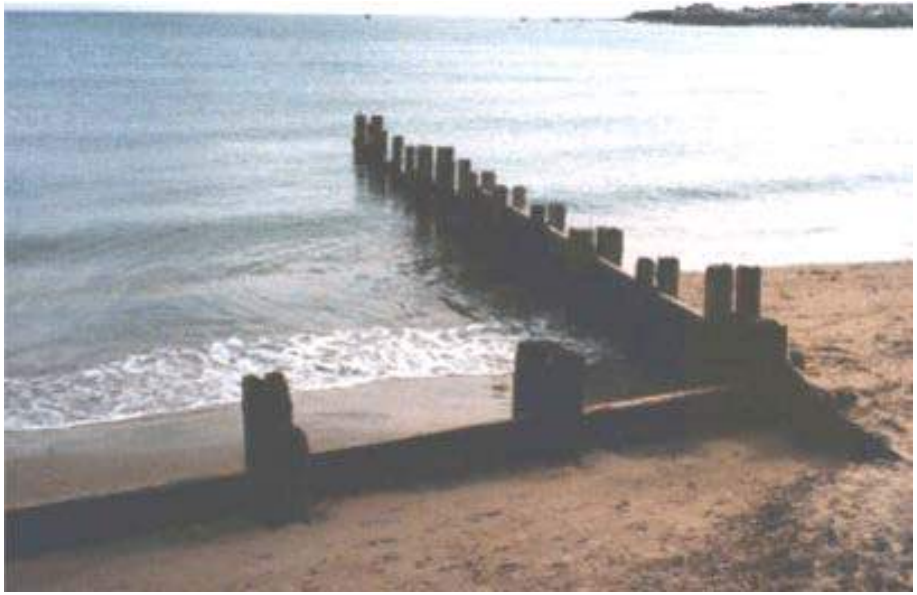

Study the photograph of Swanage Beach.

What is longshore drift?

Add an arrow to the photo to show which direction longshore drift is operating in.

Draw your own diagram to explain how longshore drift operates.

© Boardworks Ltd 2005

Learning objectives

- How do waves operate?
- What are sub-aerial processes and why are they important?
- What processes of erosion operate at the coast?
- What landforms are created by erosion?
- What processes of transport operate at the coast?
- **What landforms are created by deposition?**

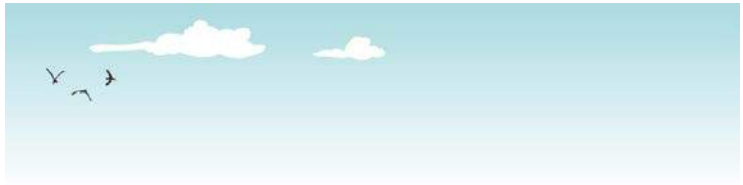

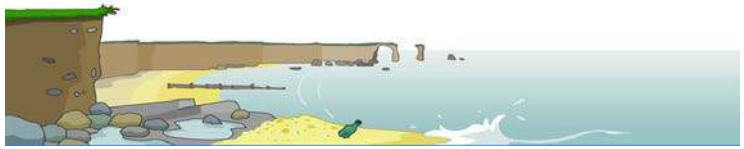

© Boardworks Ltd 2005

Landforms of coastal deposition

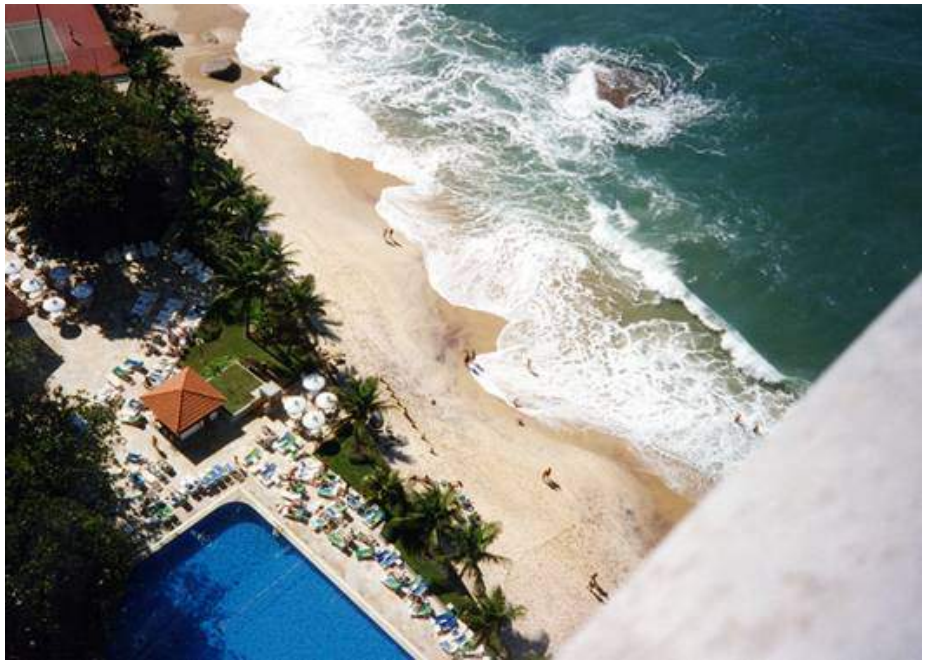

1) Beaches
2) Spits
3) Tombolos and Bars

© Boardworks Ltd 2005

How are beaches formed?

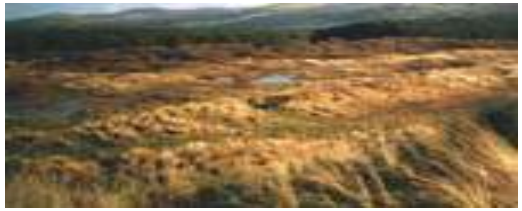

Beaches form in sheltered environments, such as bays. When the swash is stronger than the backwash, deposition occurs.

Sometimes sand from offshore bars can be blown onto the shore by strong winds.

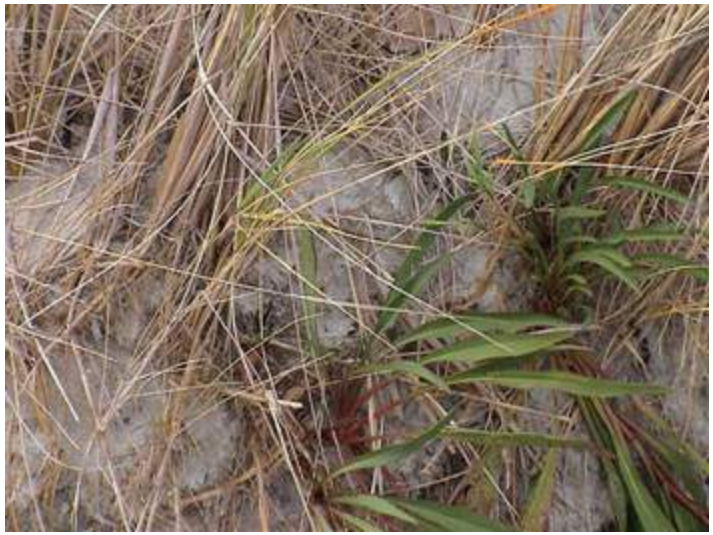

In such cases dunes may form – such as at Studland on the Dorset Coast.

© Boardworks Ltd 2005

How are spits formed?

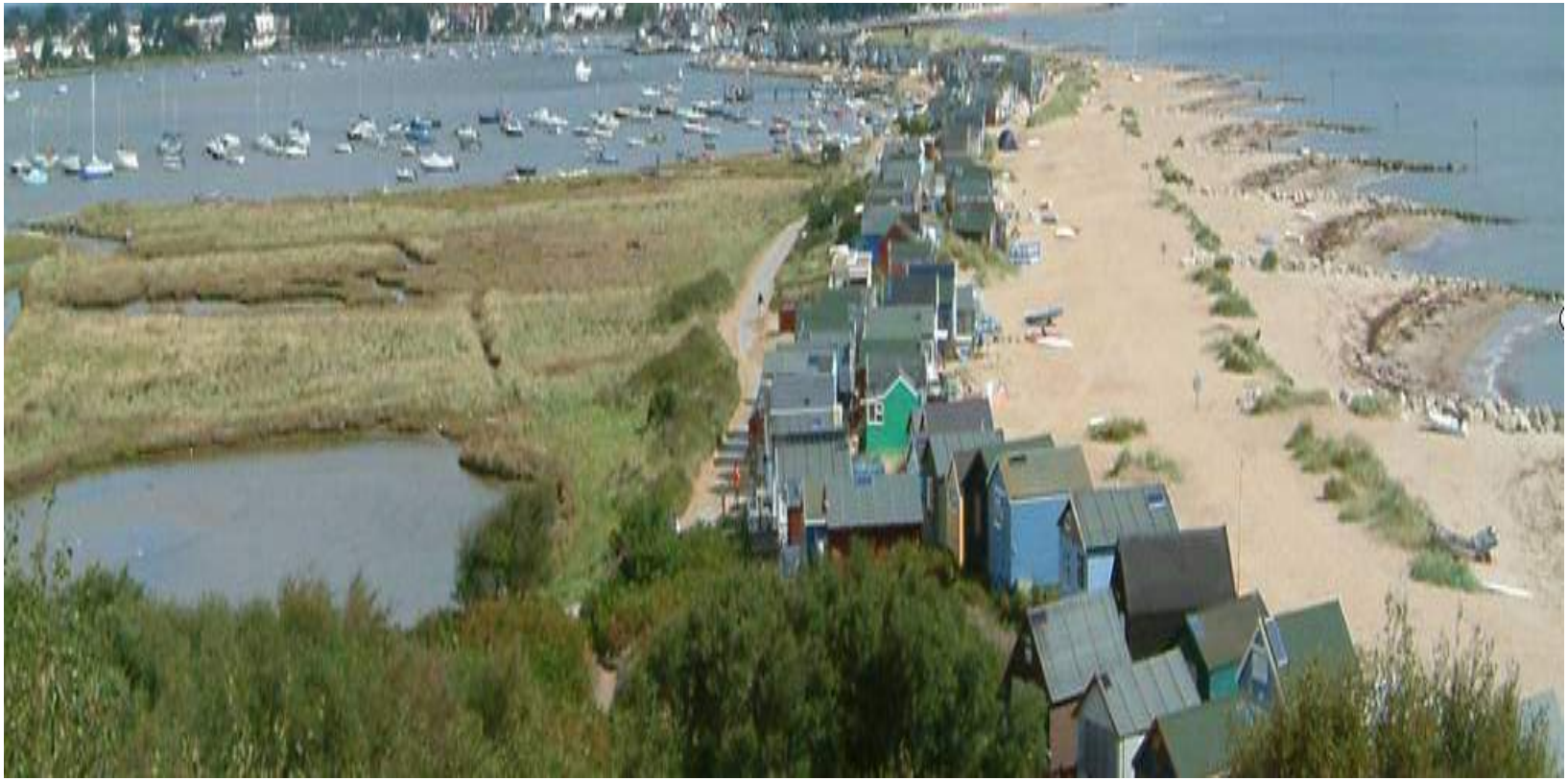

© Boardworks Ltd 2005

How are spits formed?

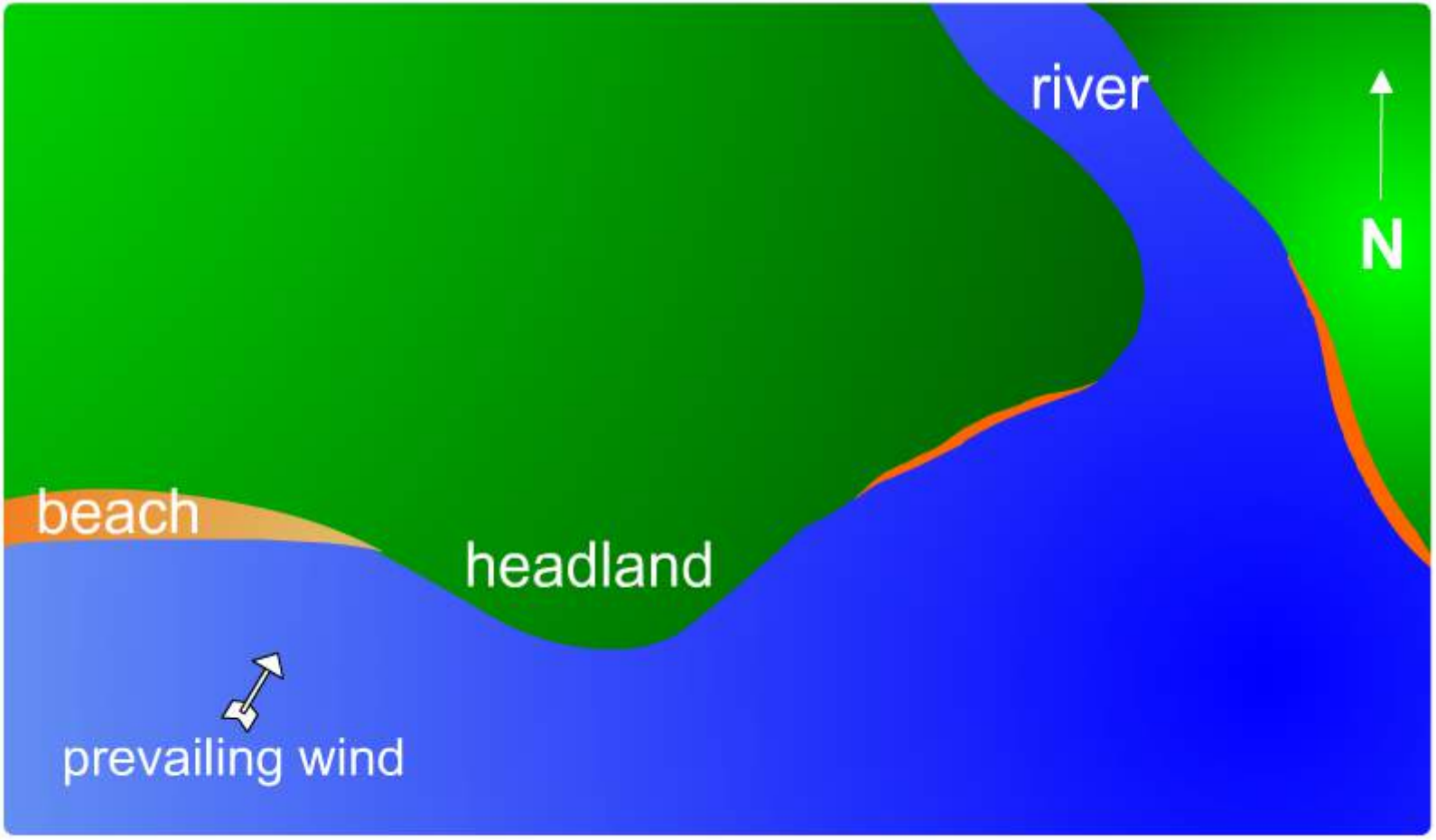

?

start

© Boardworks Ltd 2005

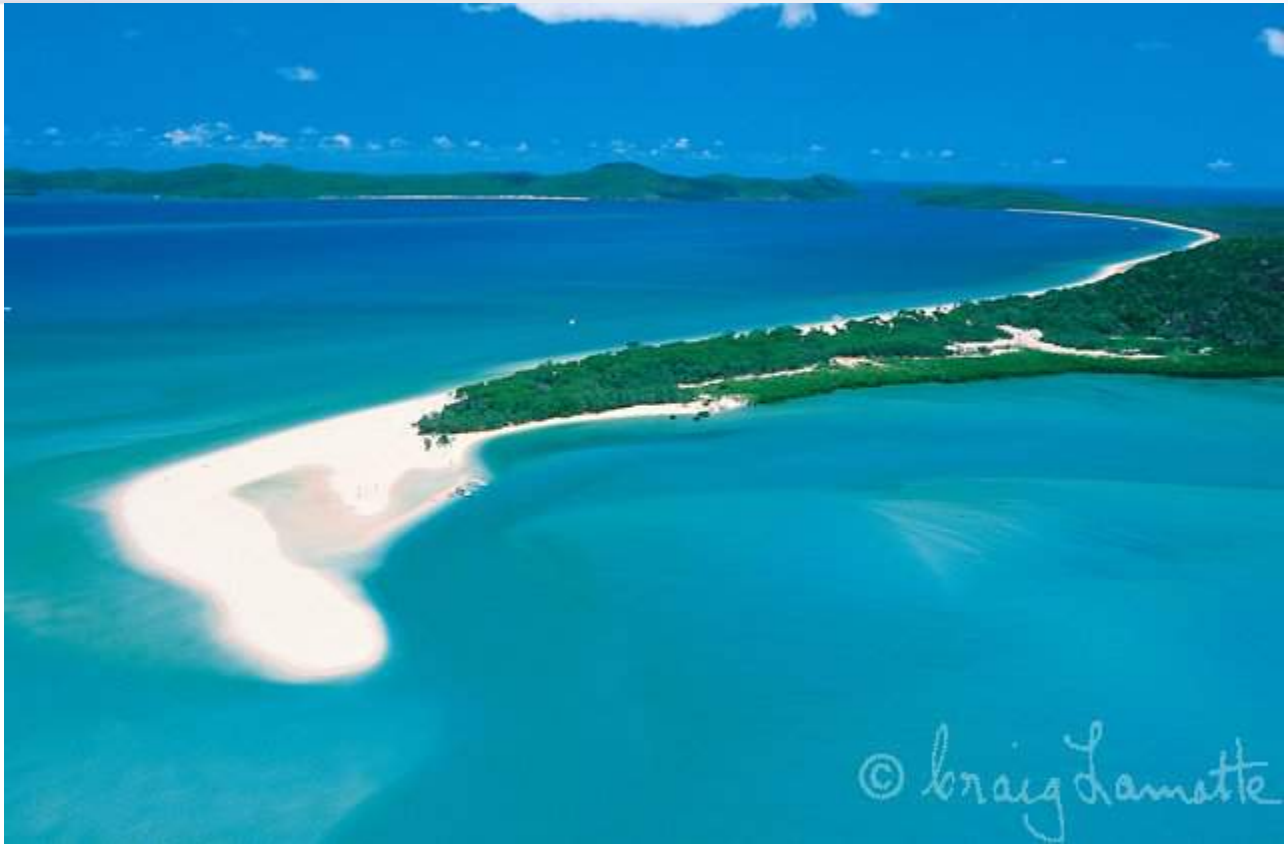

© Boardworks Ltd 2005

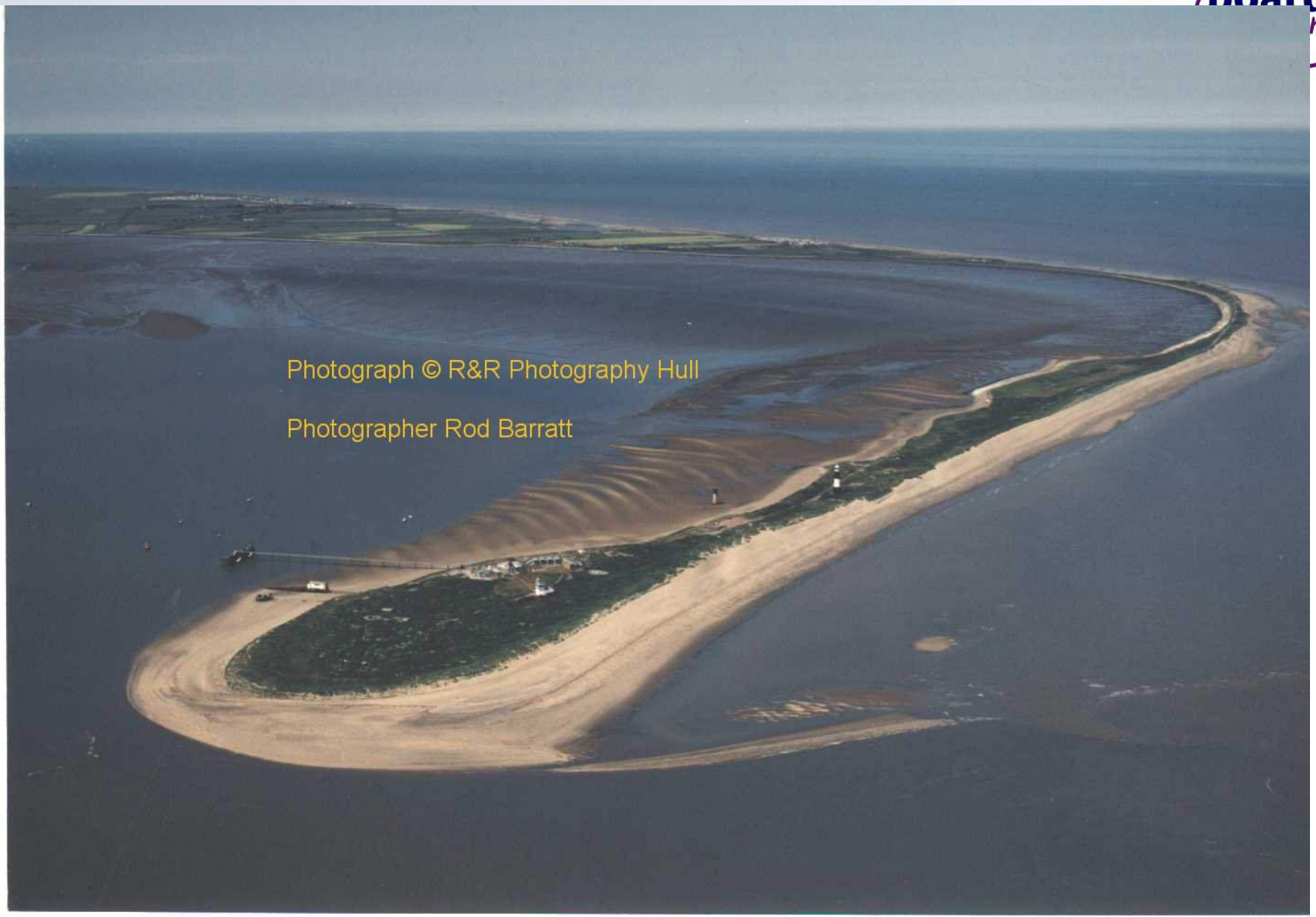

© Boardworks Ltd 2005

How are spits formed?

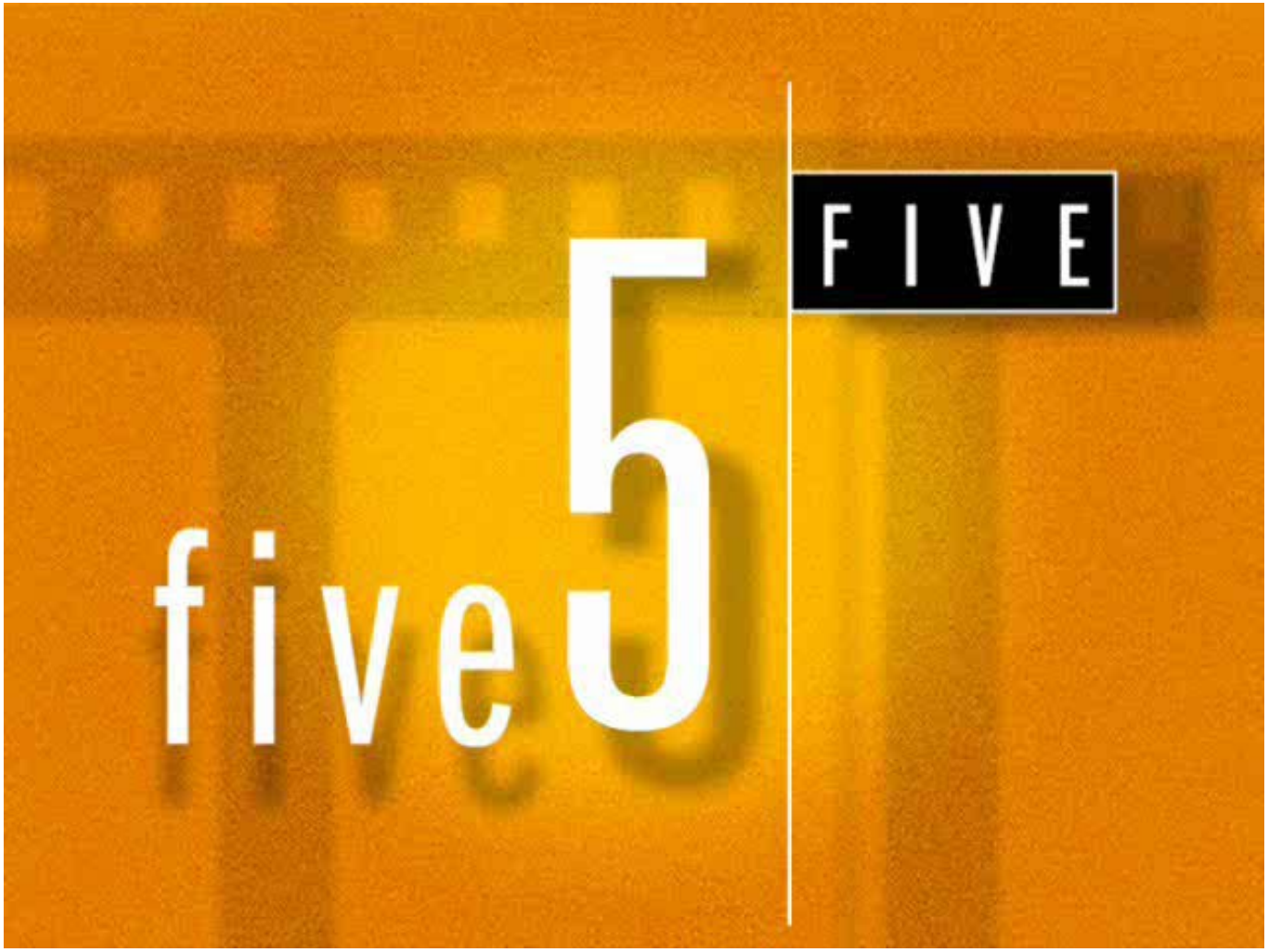

© Boardworks Ltd 2005

How are spits formed?

A spit is an accumulation of _____ with one end attached to the land and the other reaching out across an _____ or into the sea. They are features of coastal _____.
They are formed where large amounts of sediment are _____ by longshore drift and where the coastline suddenly changes direction to leave a sheltered, _____ area of water. Due to an increase in _____ more deposition can occur in the water sheltered by the _____ and the

estuary	deposition	curved	shallow
sand	waves	marsh	transported
length	current	headland	friction

© Boardworks Ltd 2005

Pagham, West Sussex

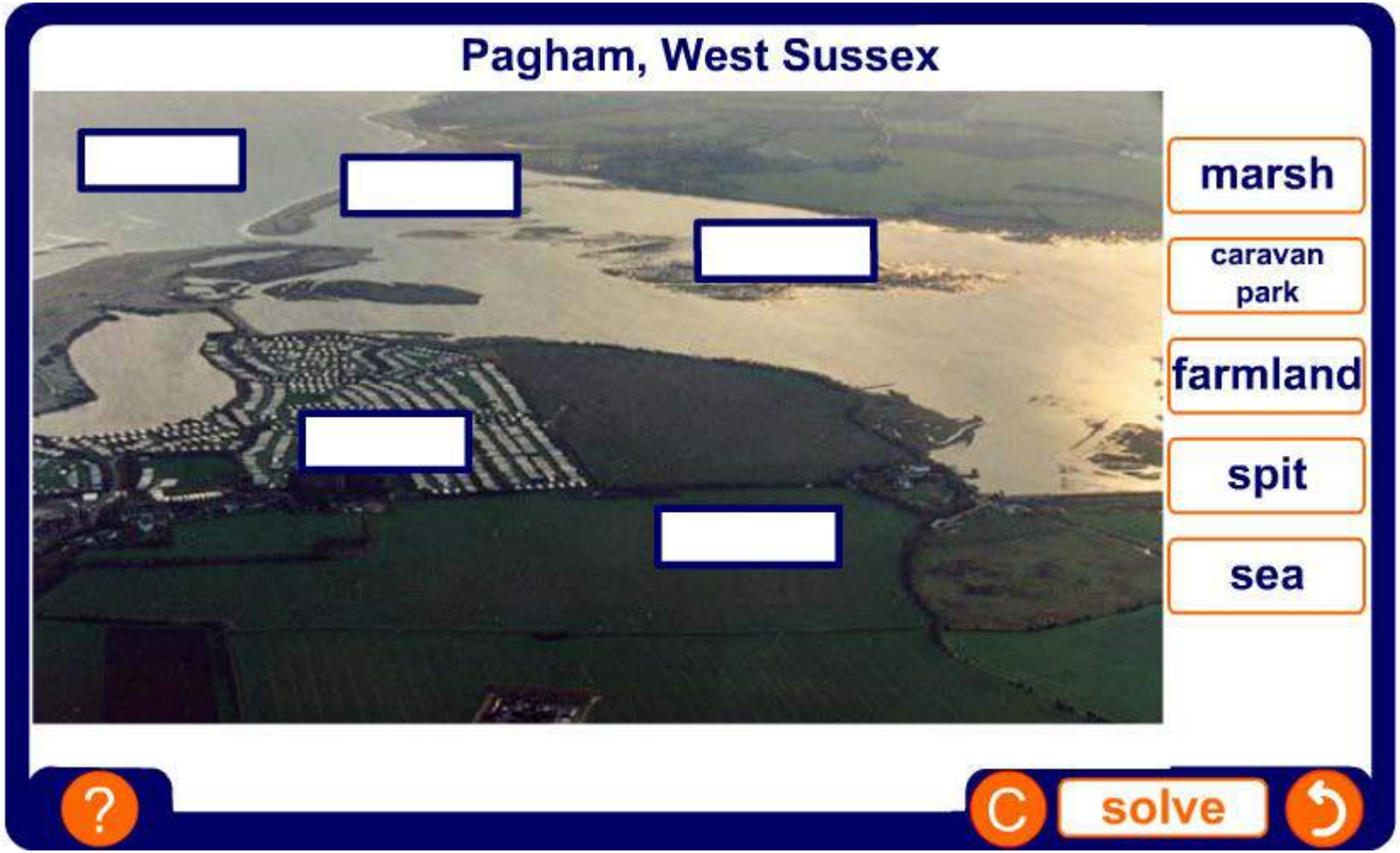

Sketch and annotate this aerial photograph using the words below.

© Boardworks Ltd 2005

What is a tombolo?

If a spit joins the mainland to an island it is called a **tombolo**.

At Chesil Beach in Dorset, the mainland is joined to the Isle of Portland.

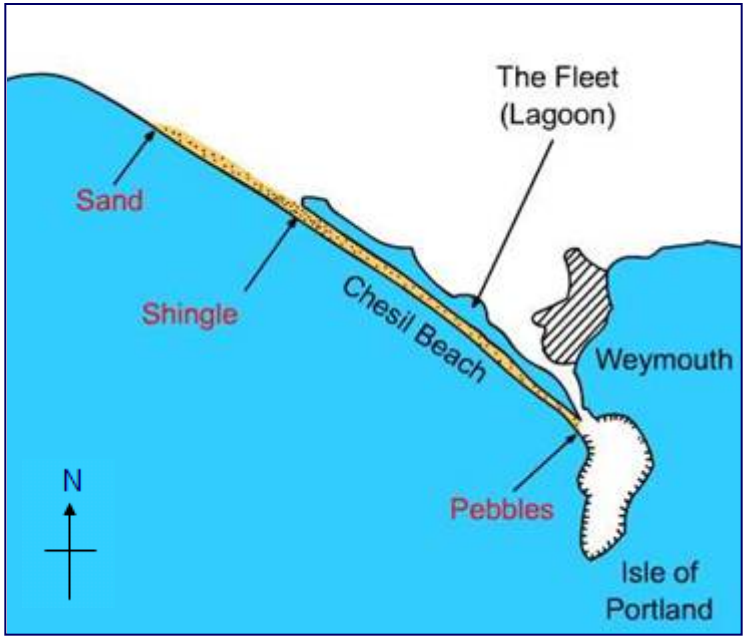

© Boardworks Ltd 2005

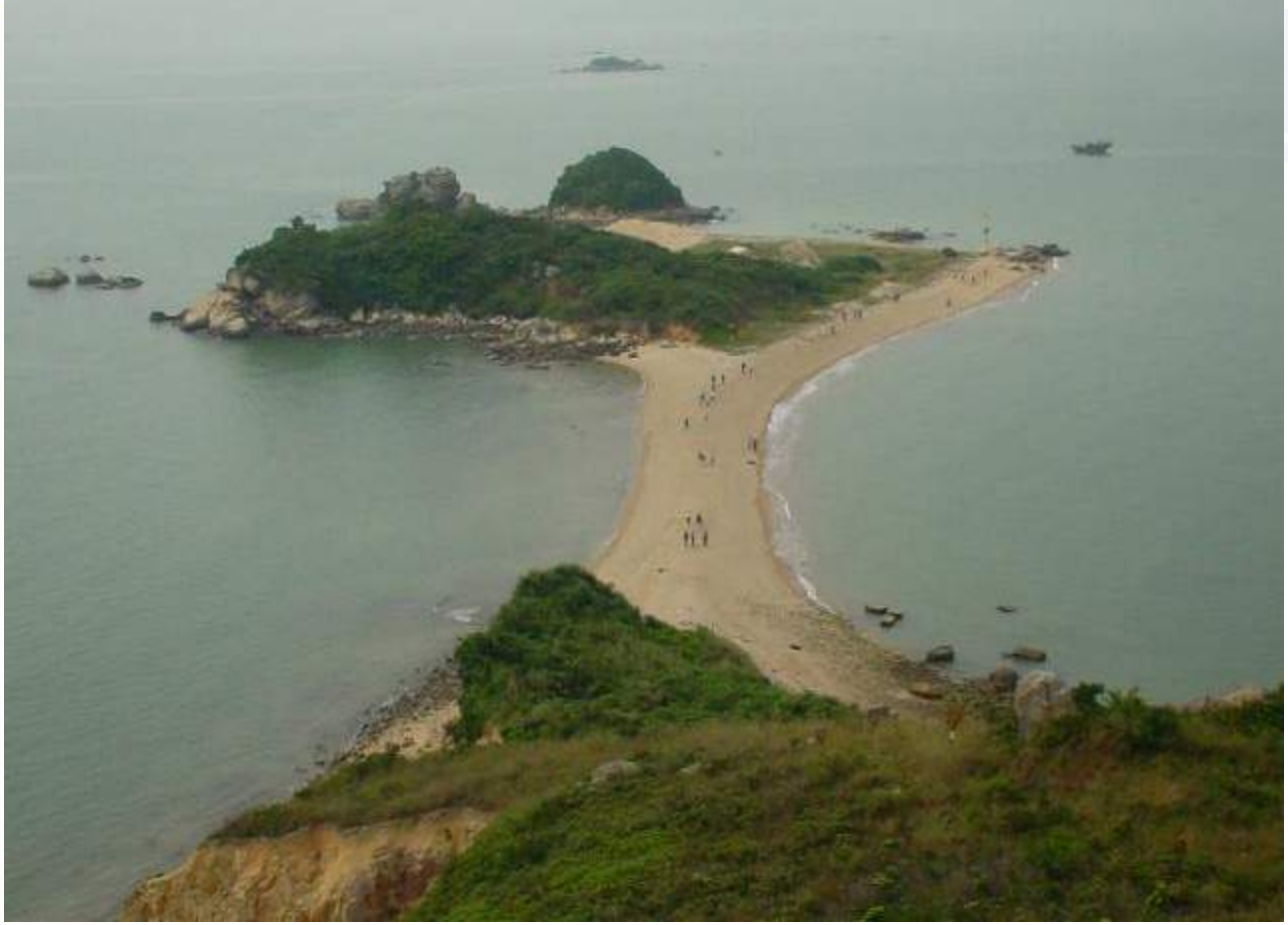

© Boardworks Ltd 2005

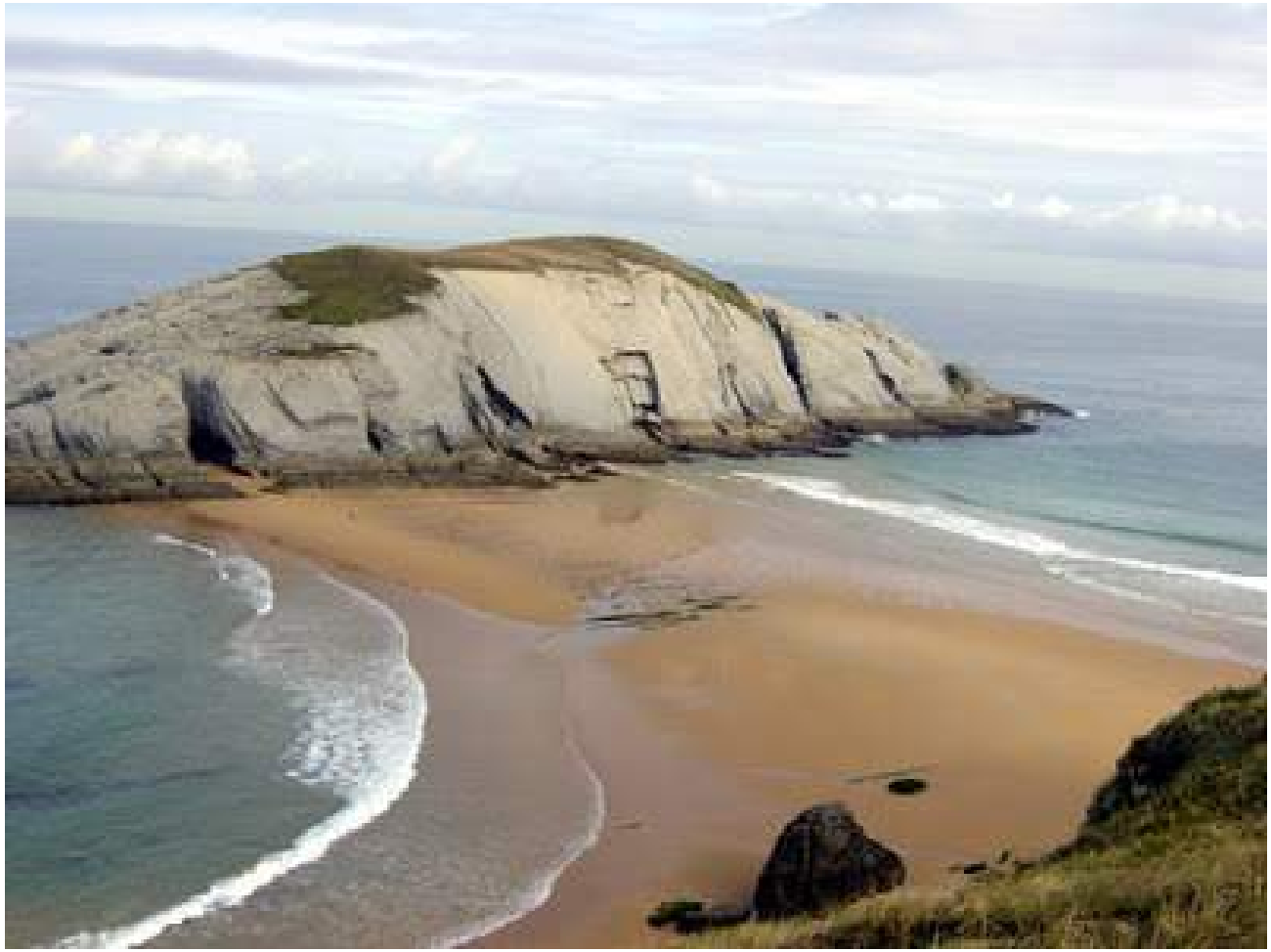

© Boardworks Ltd 2005

Chesil Beach

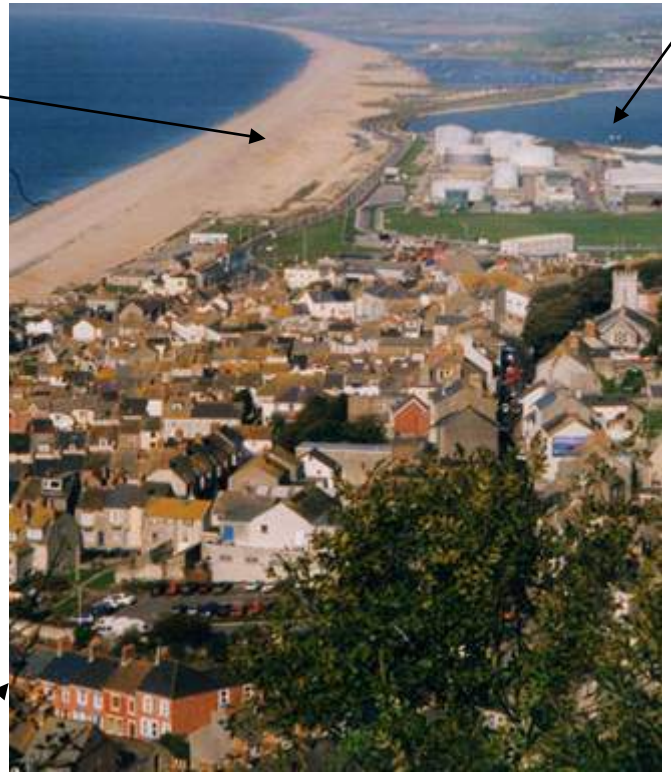

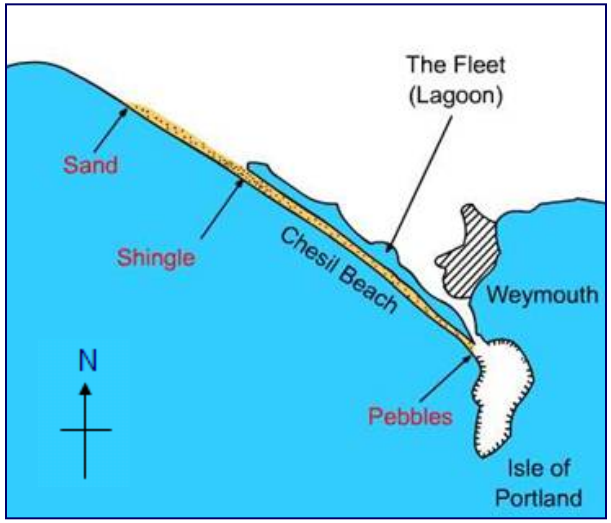

Study the photograph.

From what direction was the photograph taken?

Name features X and Y.

© Boardworks Ltd 2005

What is a bar?

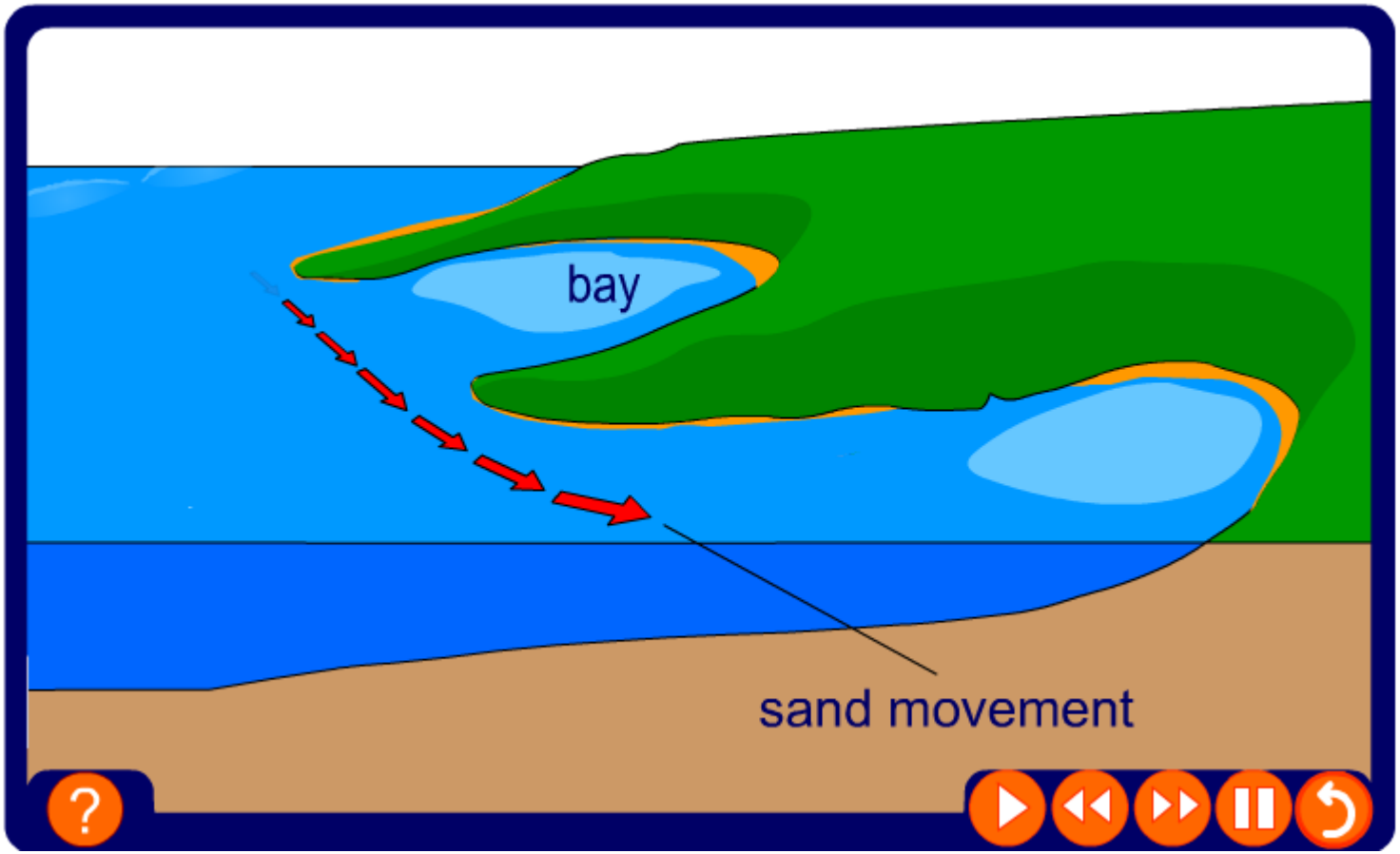

If a spit joins one part of the mainland to another it is called a **bar**.

For example, there is a bar at Orford Ness in Suffolk.

© Boardworks Ltd 2005

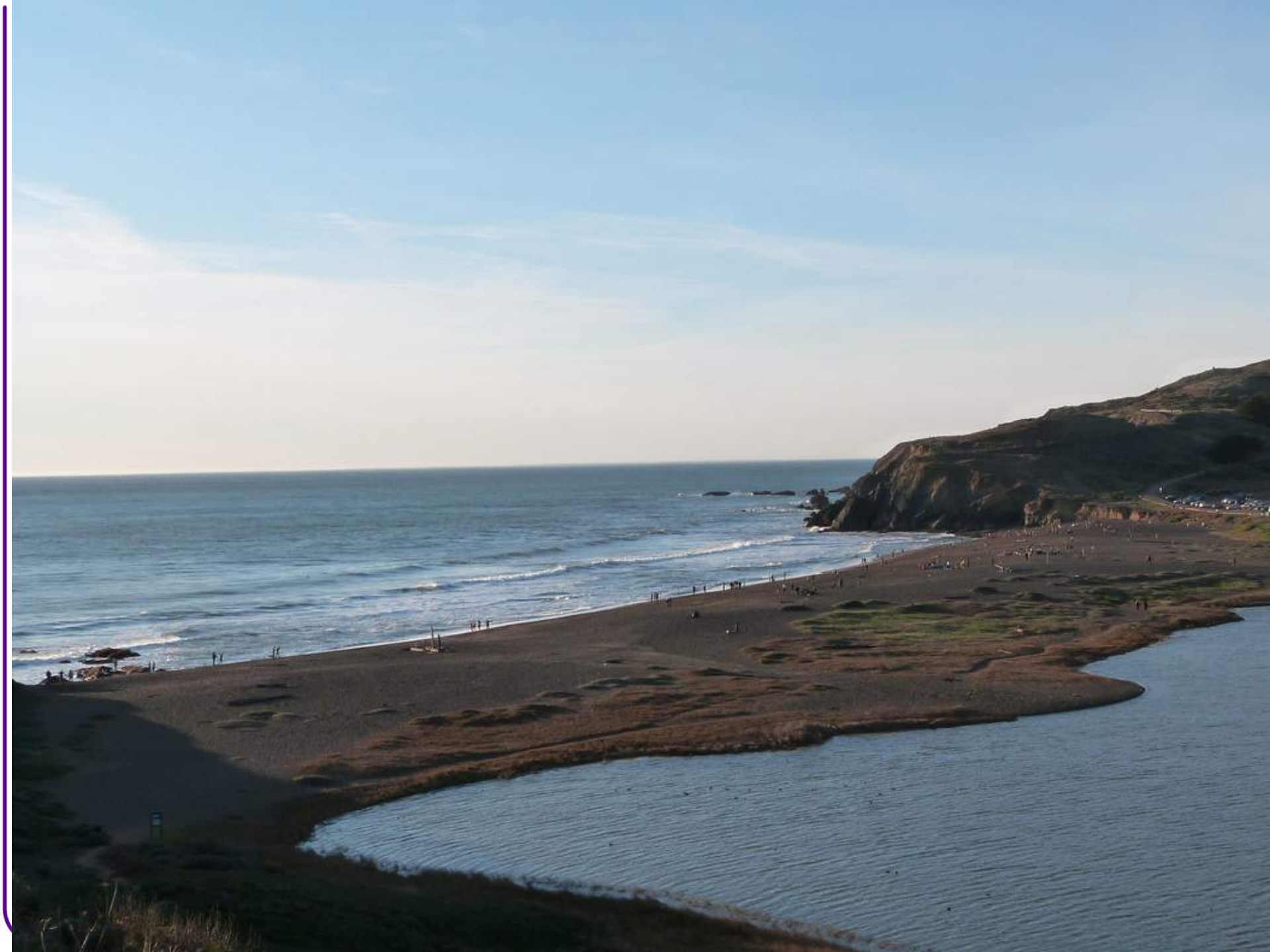

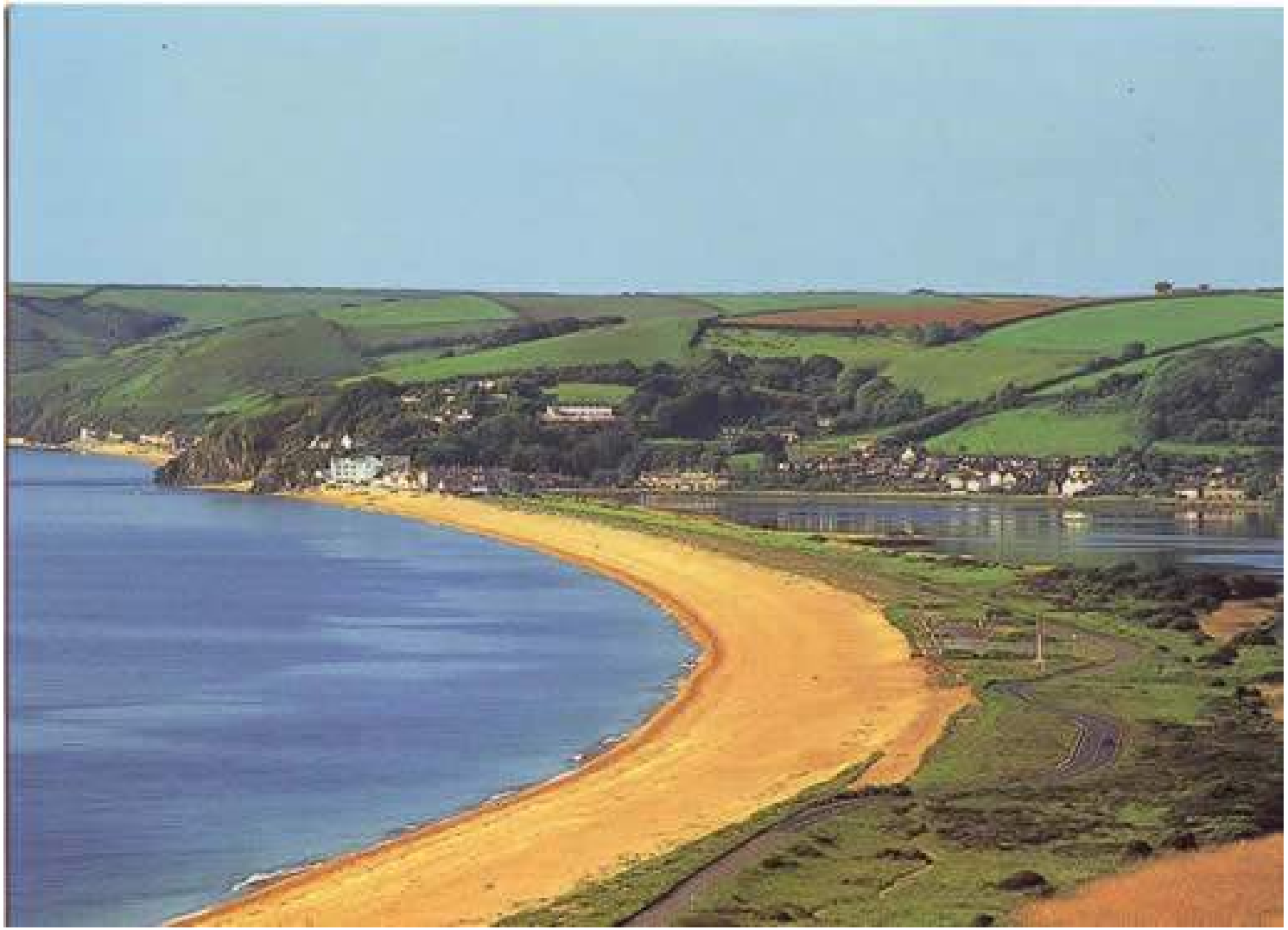

© Boardworks Ltd 2005

Coastal landforms in Studland

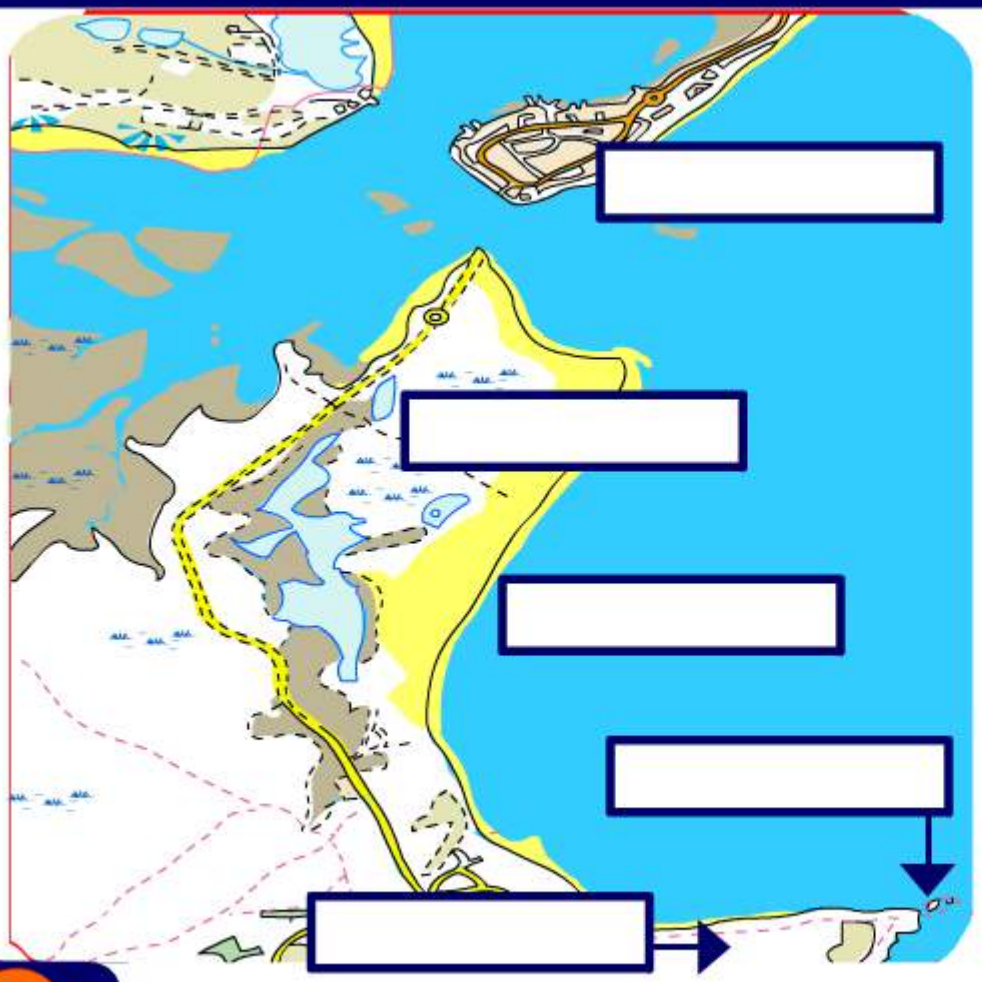

headland

bay

marsh

stacks

spit

solve

© Boardworks Ltd 2005

Erosion or deposition?

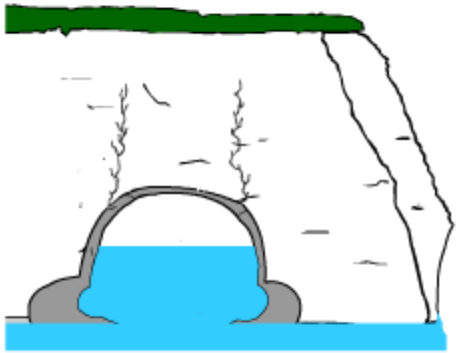

Cave

Landform of erosion

Landform of deposition

© Boardworks Ltd 2005

How much do you know about coasts?

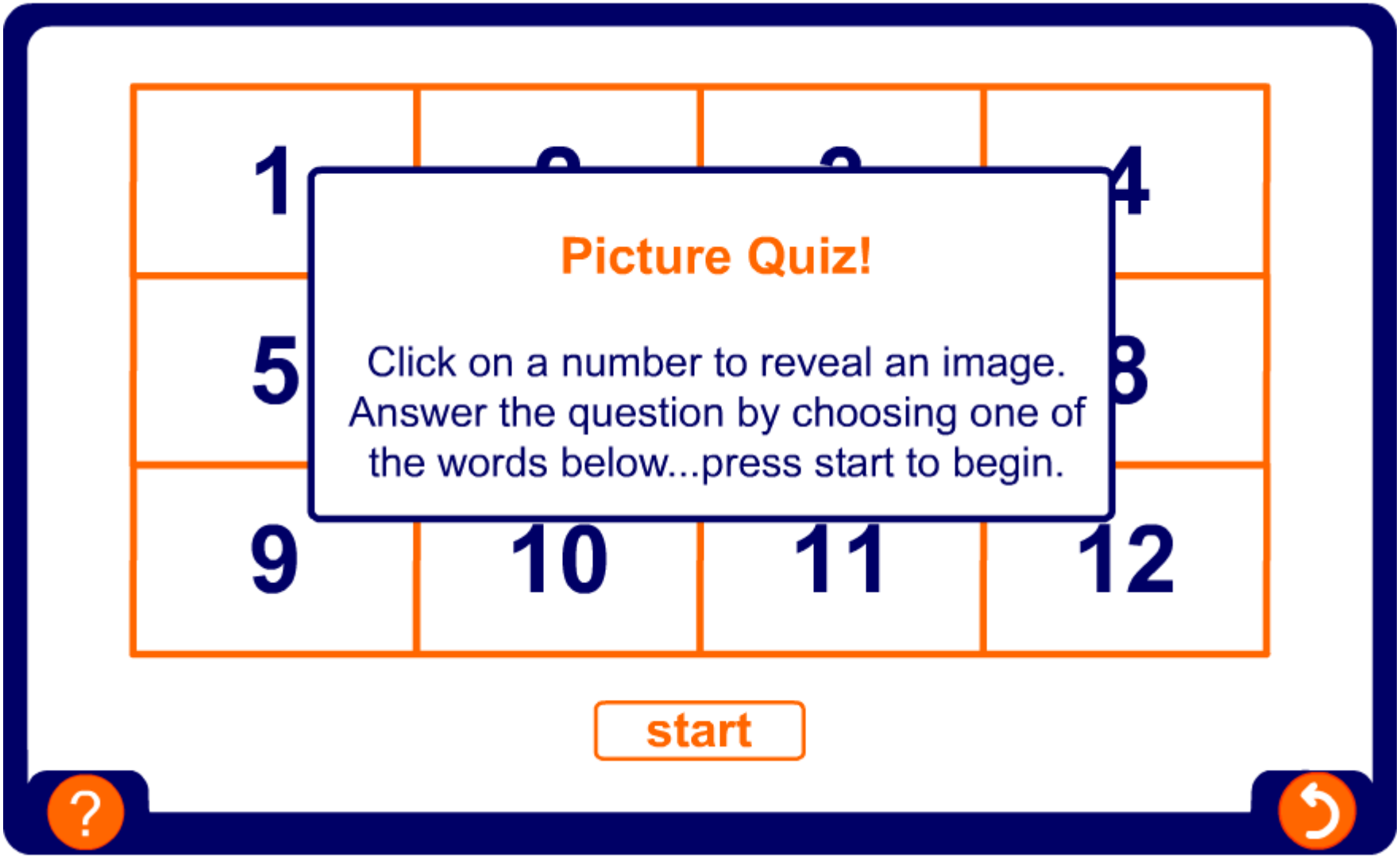

© Boardworks Ltd 2005

Key Ideas

Waves are the result of the wind blowing over the sea. They break as they approach land.

Swash and backwash describe the movement of a wave on the beach. Fetch is the distance that the wind has travelled.

Sub-aerial processes such as weathering and mass movement occur on the cliff face.

Coastal processes of erosion include hydraulic action, attrition, corrosion and abrasion.

Landforms created by erosion include headlands and bays, caves, arches, stacks and stumps.

Longshore drift is a method of coastal transport.

Landforms created by deposition include beaches, spits, tombolos and bars.

© Boardworks Ltd 2005

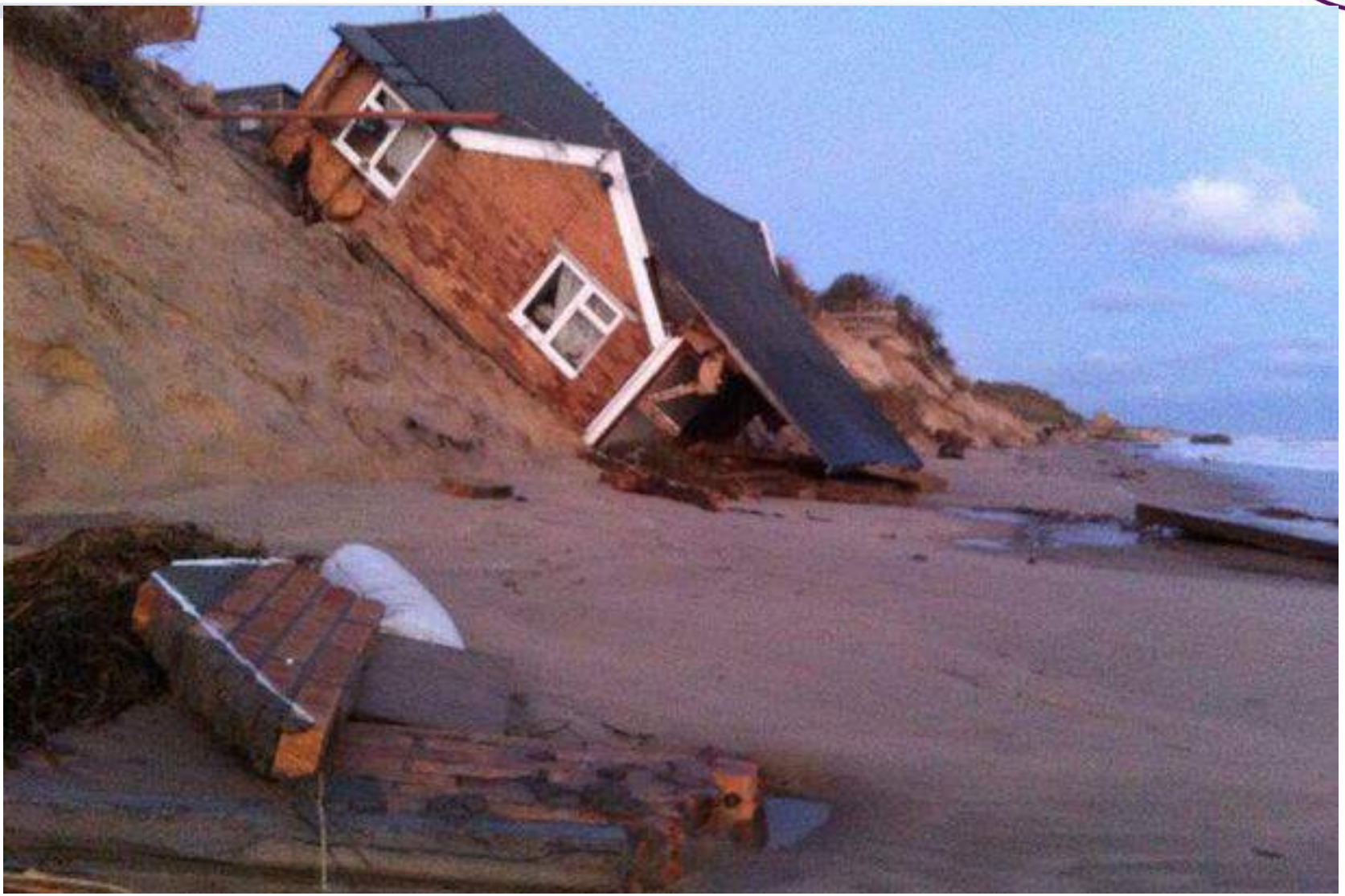

© Boardworks Ltd 2005